GEOMETRİK ŞEKİLLER

KARE

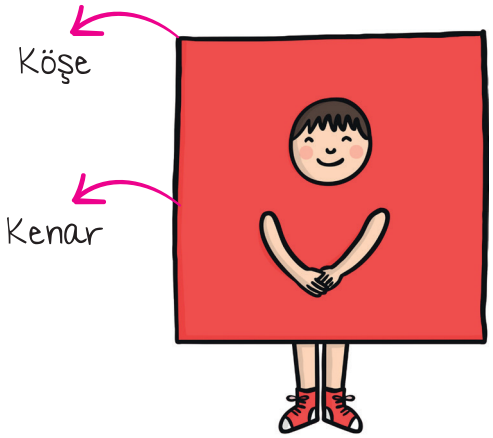

- 4 köşesi vardır.
- 4 kenarı vardır.
- 4 kenarının uzunluğu birbirine eşittir.

DİKDÖRTGEN

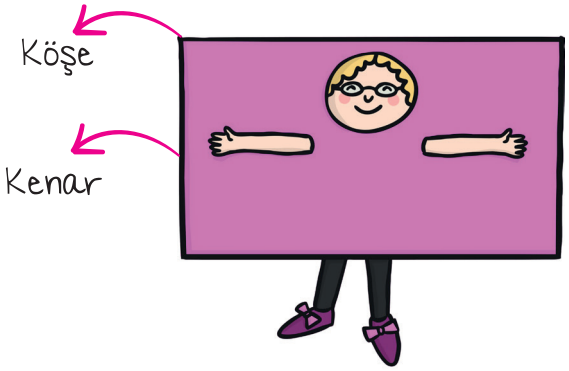

- 4 köşesi vardır.
- 4 kenarı vardır.
- Karşılıklı kenarlarının uzunluğu birbirine eşittir.

ÜÇGEN

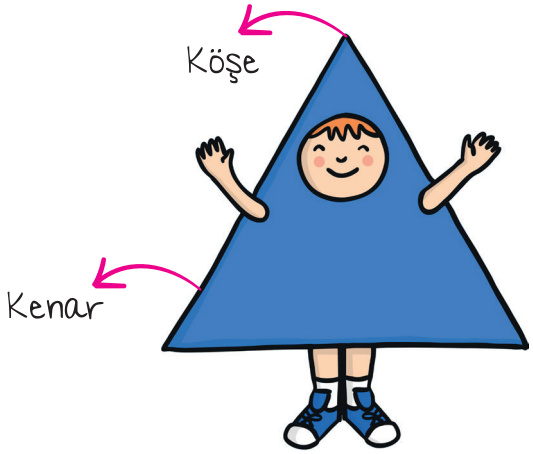

- 3 köşesi vardır.
- 3 kenarı vardır.

ÇEMBER

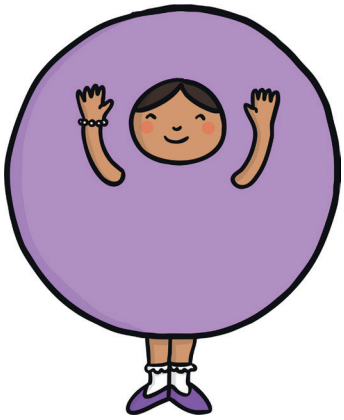

- Kenarı yoktur.
- Köşesi yoktur.

ilkokul1.com

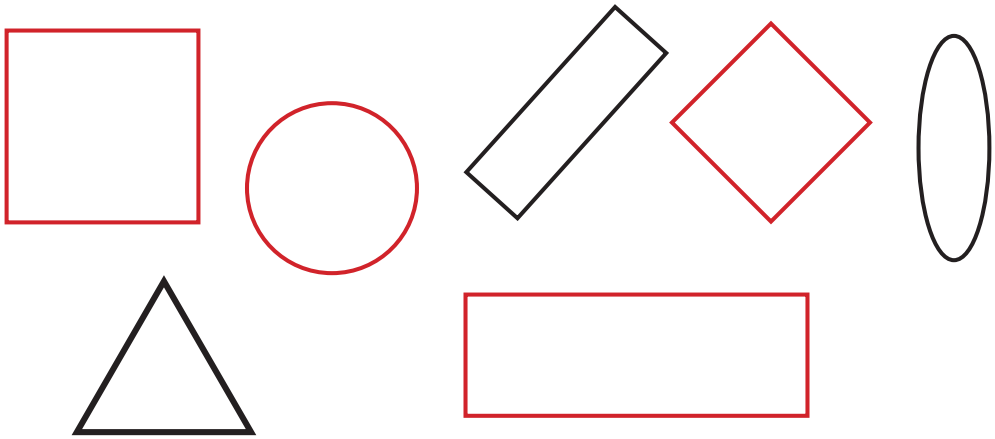

● Aşağıdaki şekilleri kenar ve köşe sayılarına göre tabloya yazınız.

Köşesiz Şekiller	Kenarsız Şekiller	Üç Köşeli Şekiller	Üç Kenarlı Şekiller	Dört Köşeli Şekiller	Dört Kenarlı Şekiller

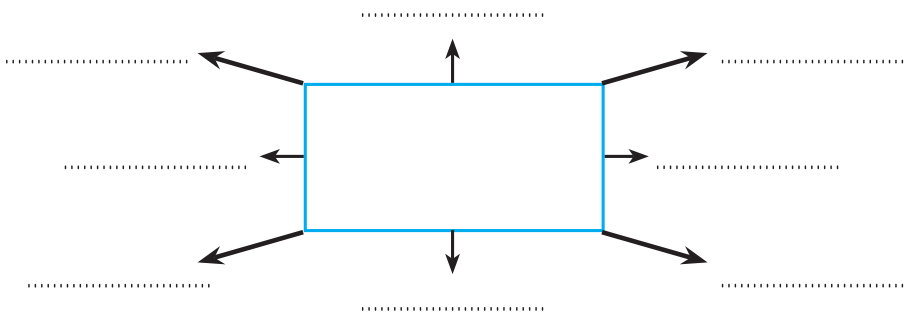

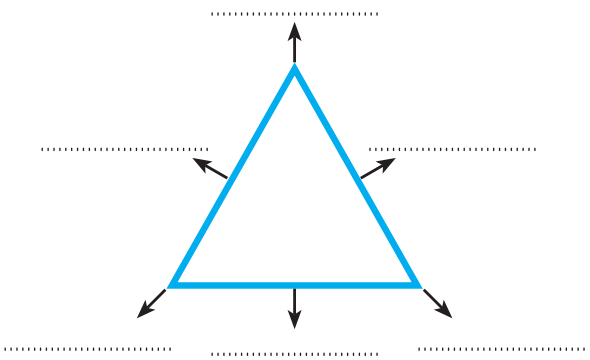

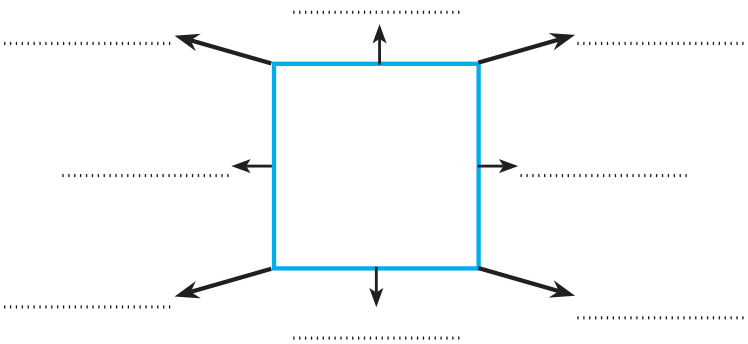

● Aşağıdaki geometrik şekillerin oklarla gösterilen kısımlarına köşe ya da kenar sözcüklerinden uygun olanı yazınız

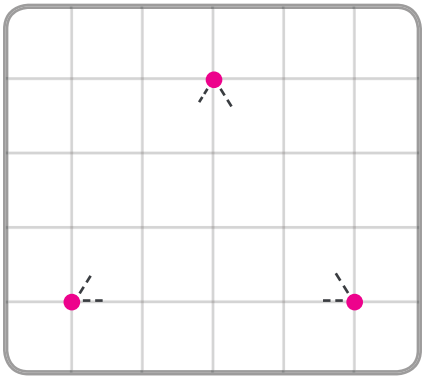

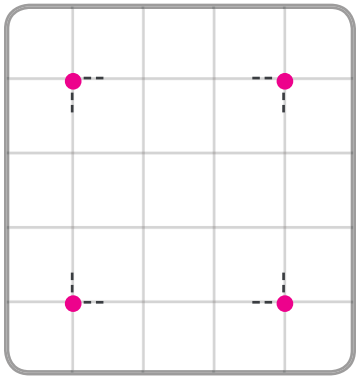

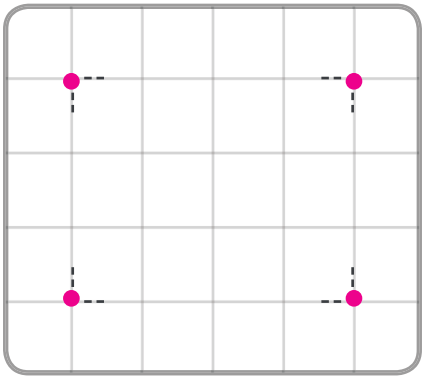

● Aşağıda köşeleri verilen şekilleri çizerek tamamlayınız. Oluşan şekillerin isimlerini yazınız.

....

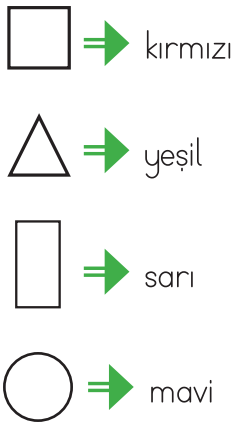

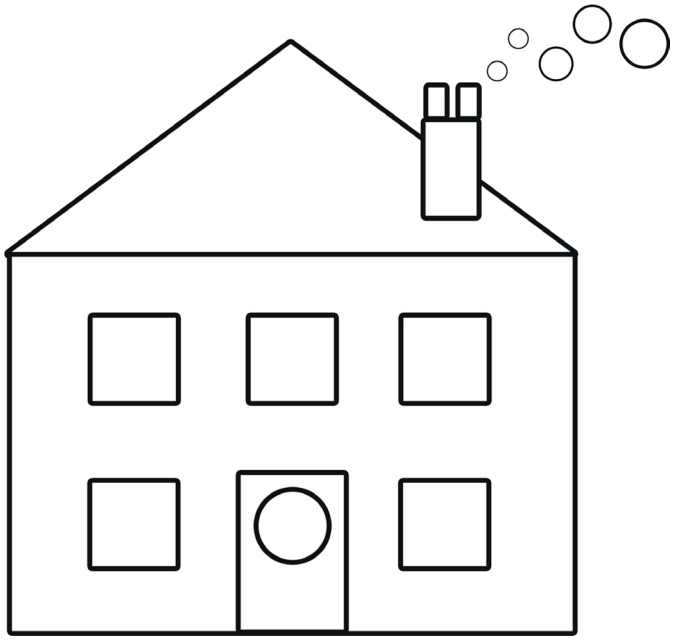

● Aşağıdaki geometrik şekillerle oluşturulan yapıların nelerden oluştuğunu yazıp şekilleri belirtilen renklerle boyayınız.

..... tane dikdörtgen

..... tane kare

..... tane çember

..... tane üçgen

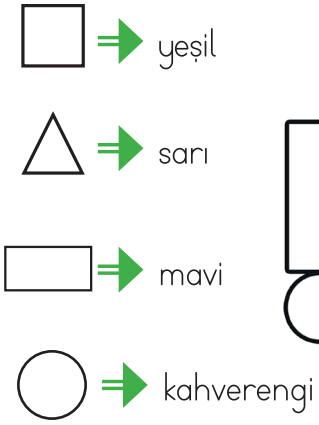

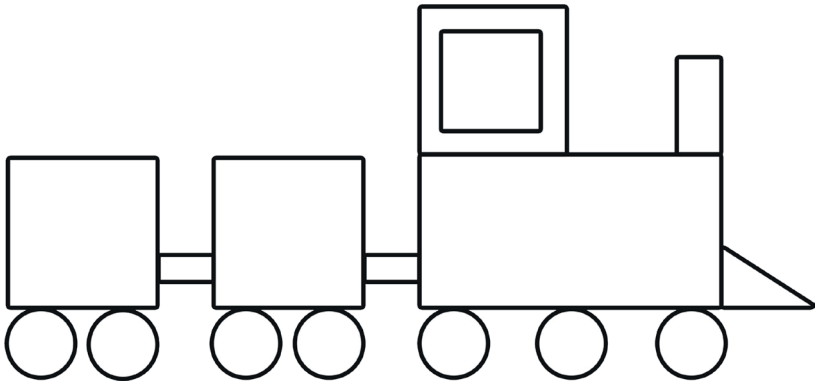

..... tane dikdörtgen

..... tane kare

..... tane çember

..... tane üçgen

GEOMETRİK ROBOT

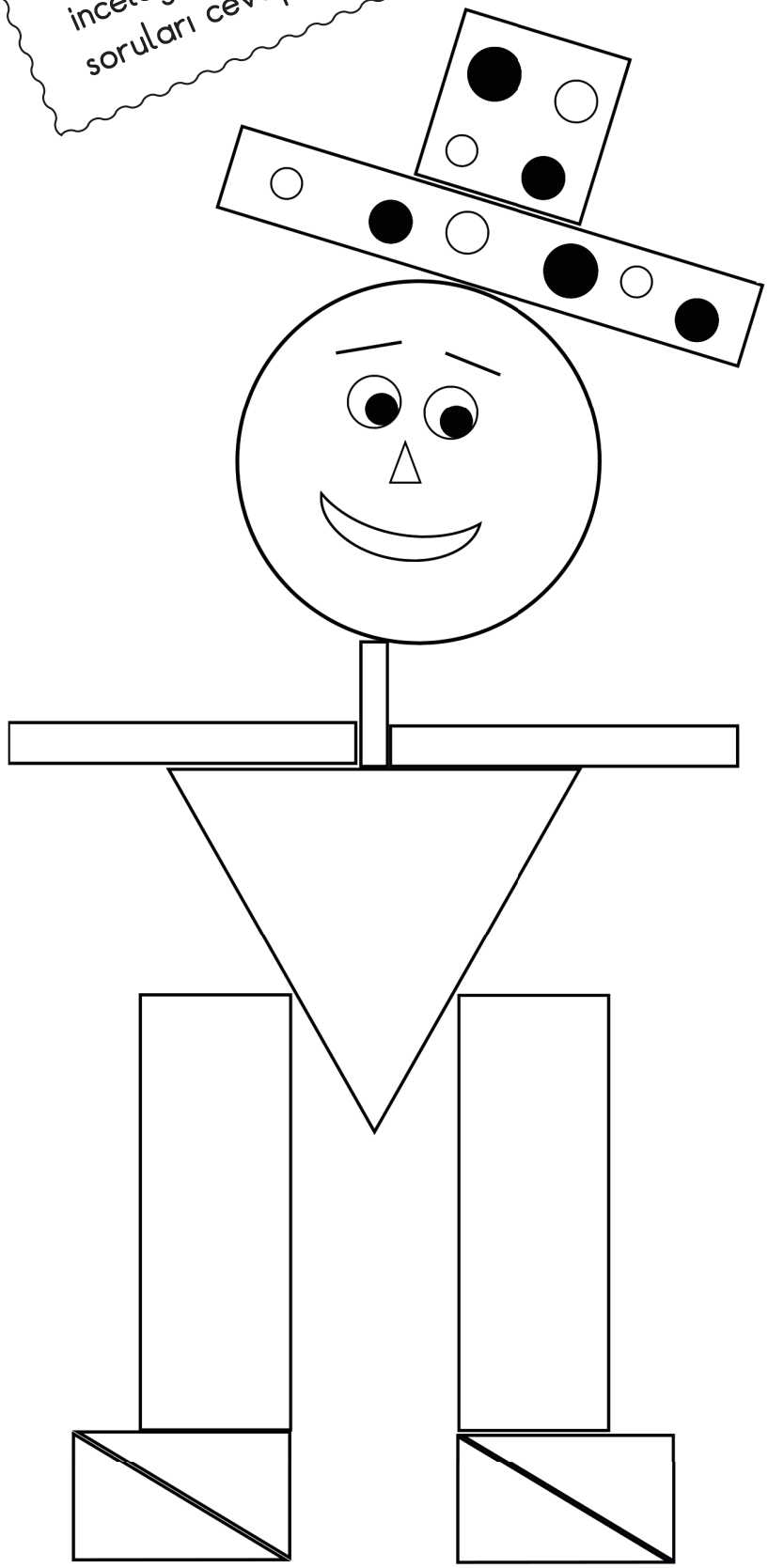

Aşağıdaki şekli inceleyelim. Ardından soruları cevaplayalım.

Şapkamda:

..... tane çember

..... tane kare

..... tane dikdörtgen

..... tane üçgen

Yüzümde:

..... tane çember

..... tane kare

..... tane dikdörtgen

..... tane üçgen

Kollarım:

..... şeklinden oluşur.

Gövdem:

..... şeklinden oluşur.

Bacaklarım:

..... şeklinden oluşur.

Ayaklarım:

..... şeklinden oluşur.

GEOMETRİK ŞEKİL AVI

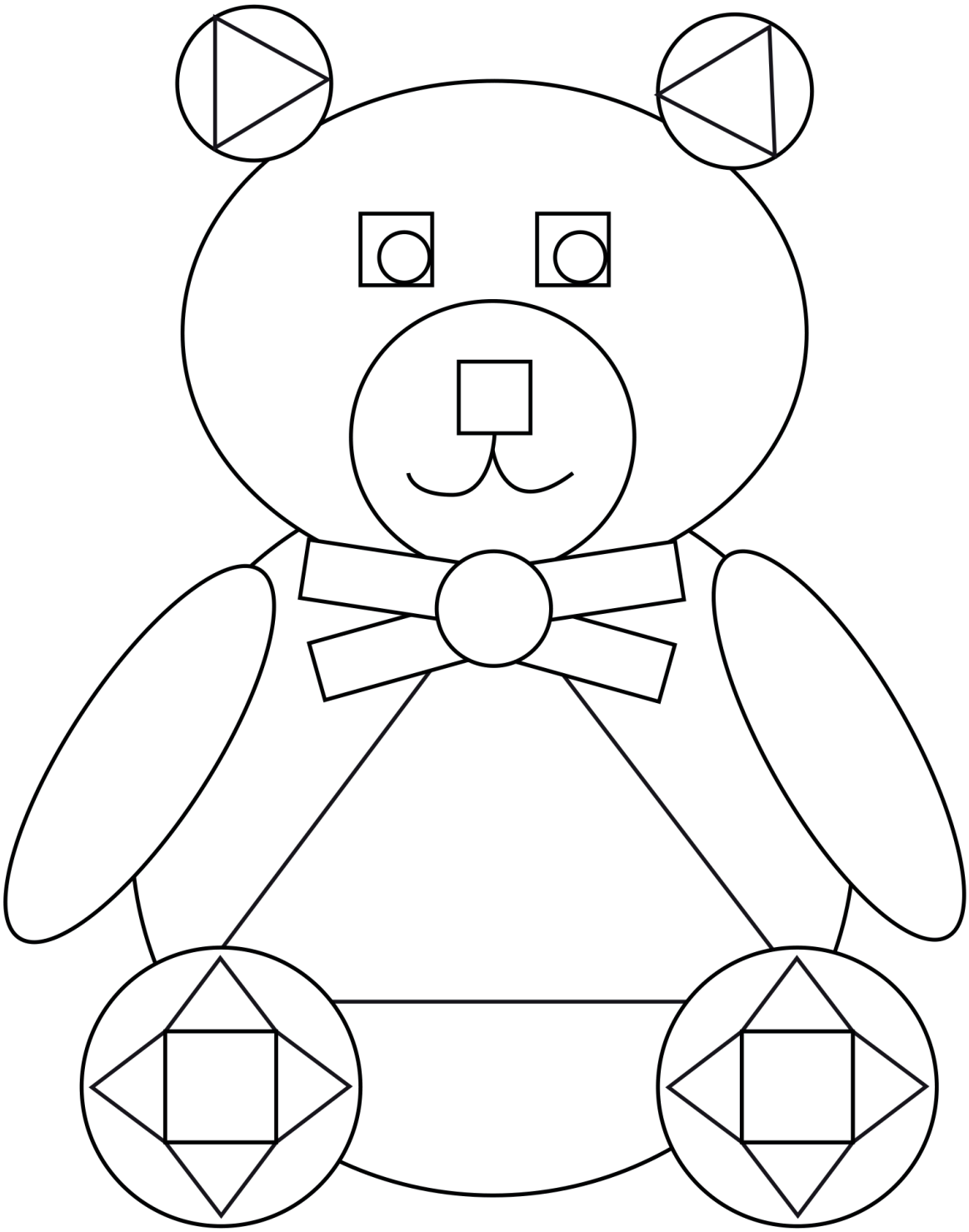

Ayıcıkta bulunan geometrik şekilleri sayıp aşağıdaki kutucukların içine yazalım. Ardından belirtilen renklere boyayalım.

- Kare - Yeşil
- Dikdörtgen - Kırmızı
- Üçgen - Turuncu
- Çember - Mavi
- Elips - Sarı

● Aşağıdaki görsellerin benzedikleri geometrik şekillerin adlarını altına yazınız.

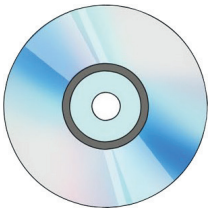

.....

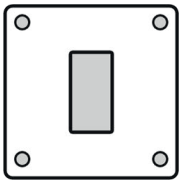

.....

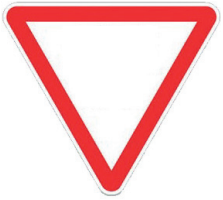

.....

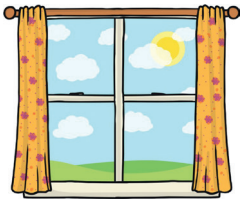

.....

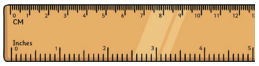

.....

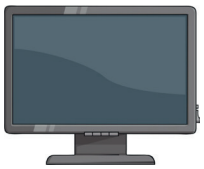

.....

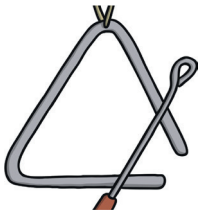

.....

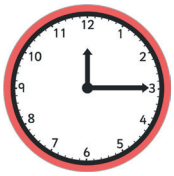

.....

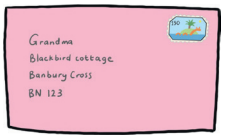

.....

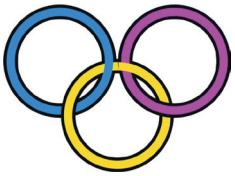

.....

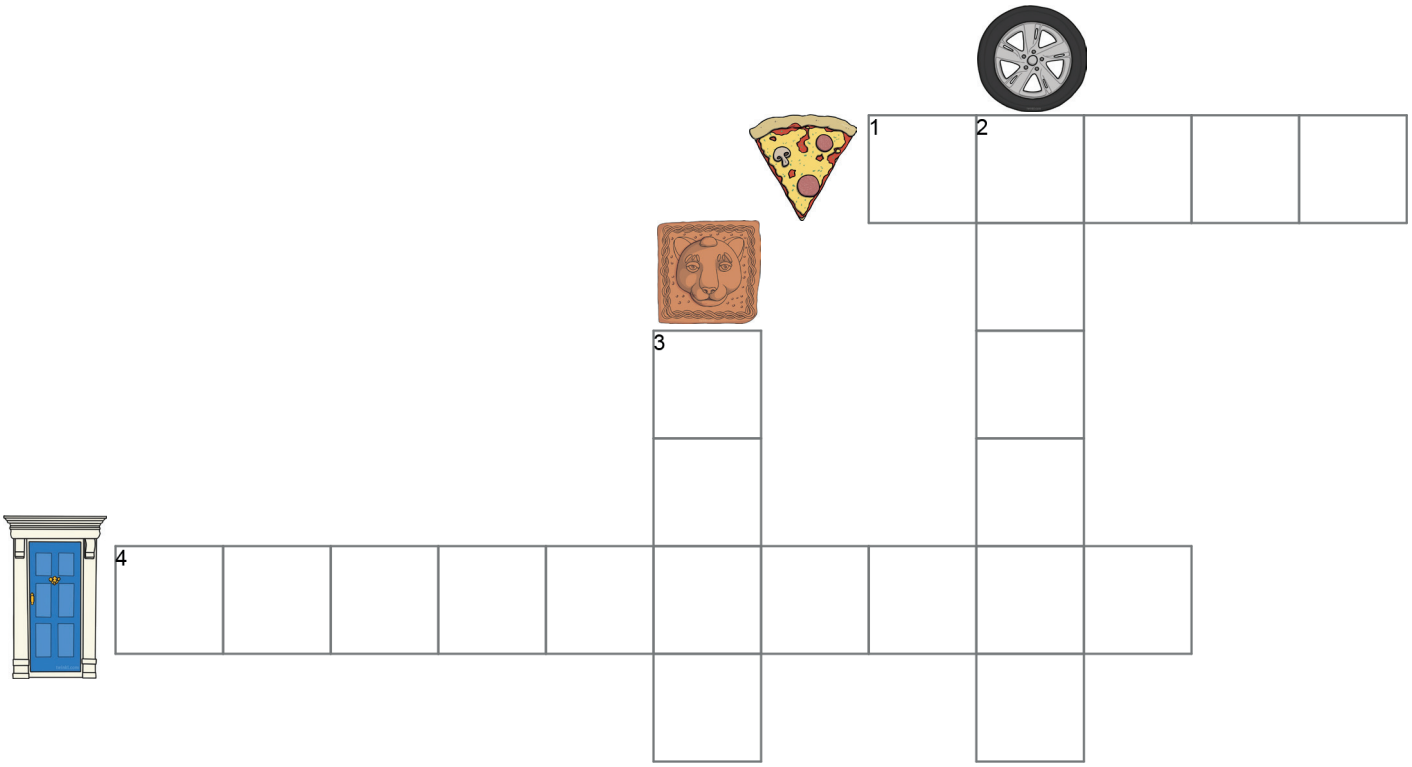

● Aşağıdaki görsellerin benzedikleri geometrik şekillerin adlarını bulmacaya yazınız.

GEOMETRİK KALE -1-

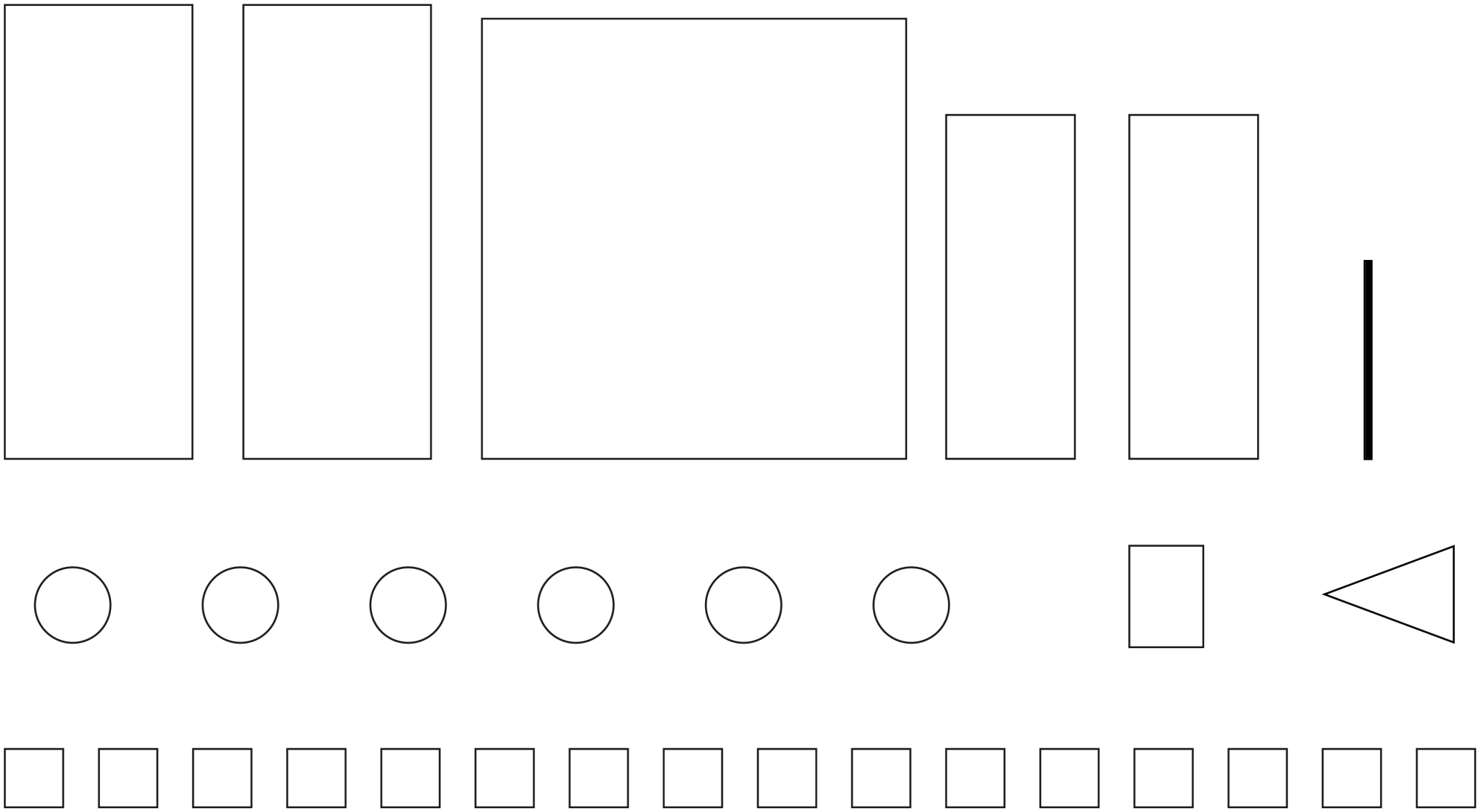

ilkokul1.com

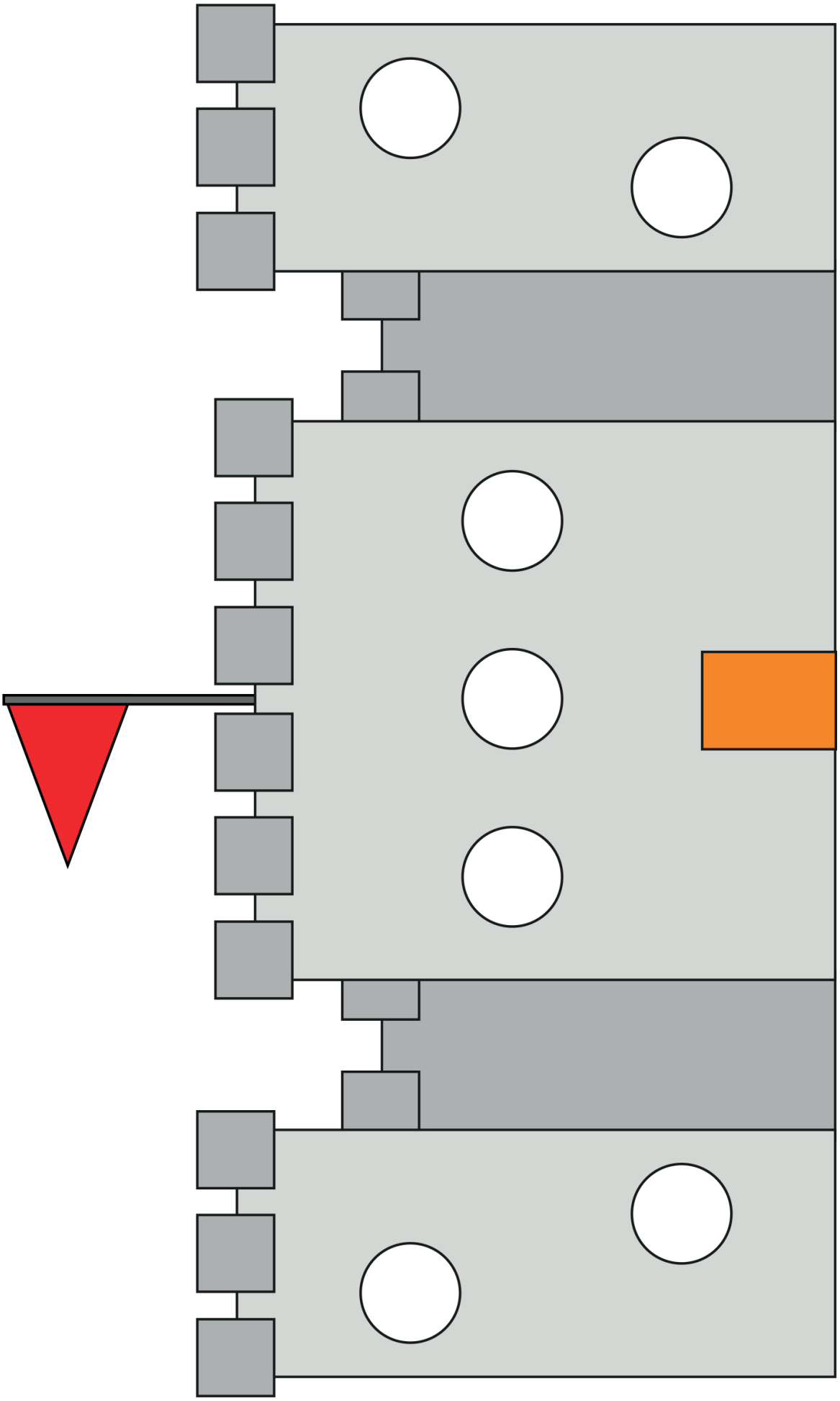

ilkokul1.com

GEOMETRİK KALE -2-

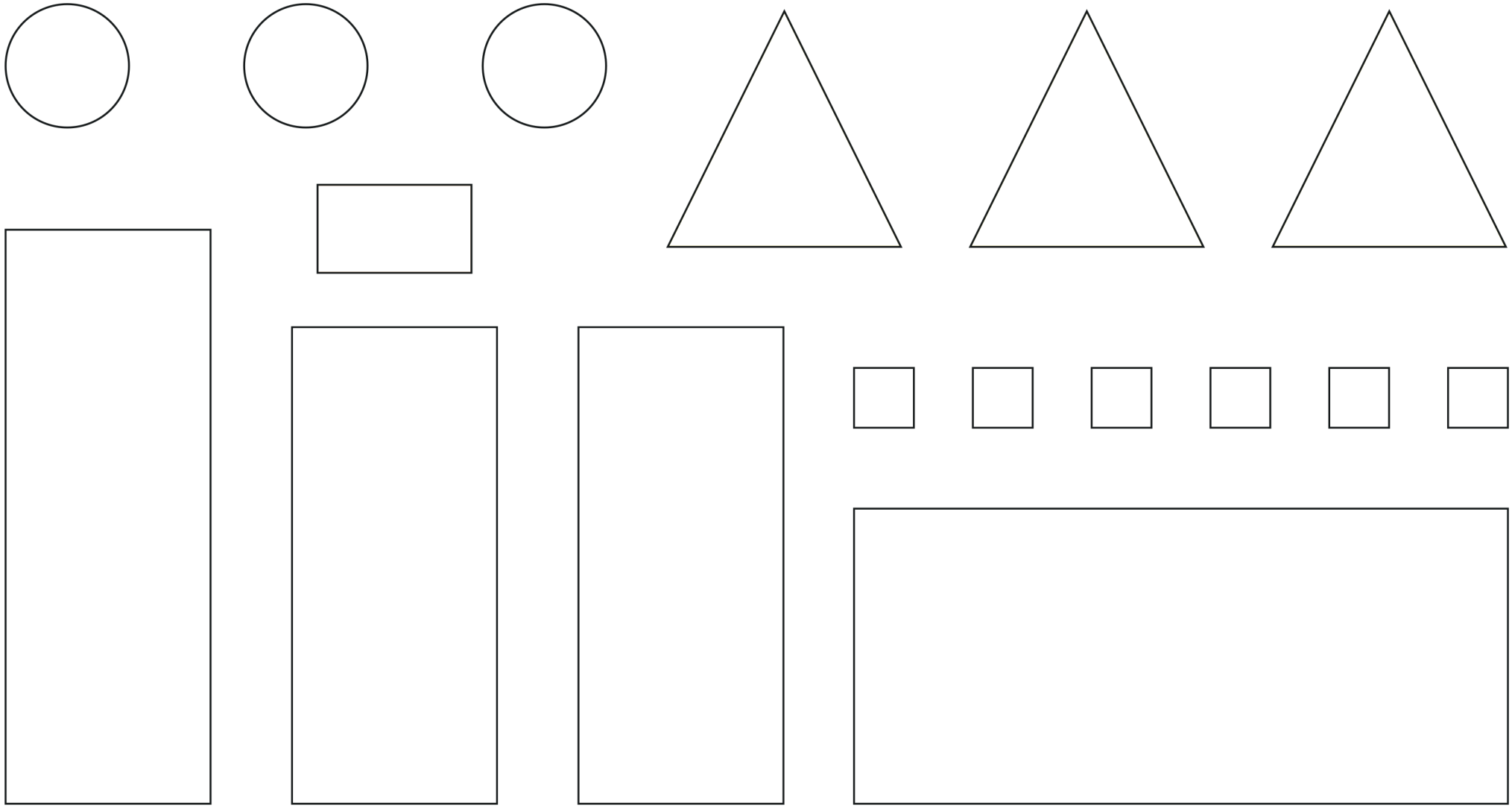

ilkokul1.com

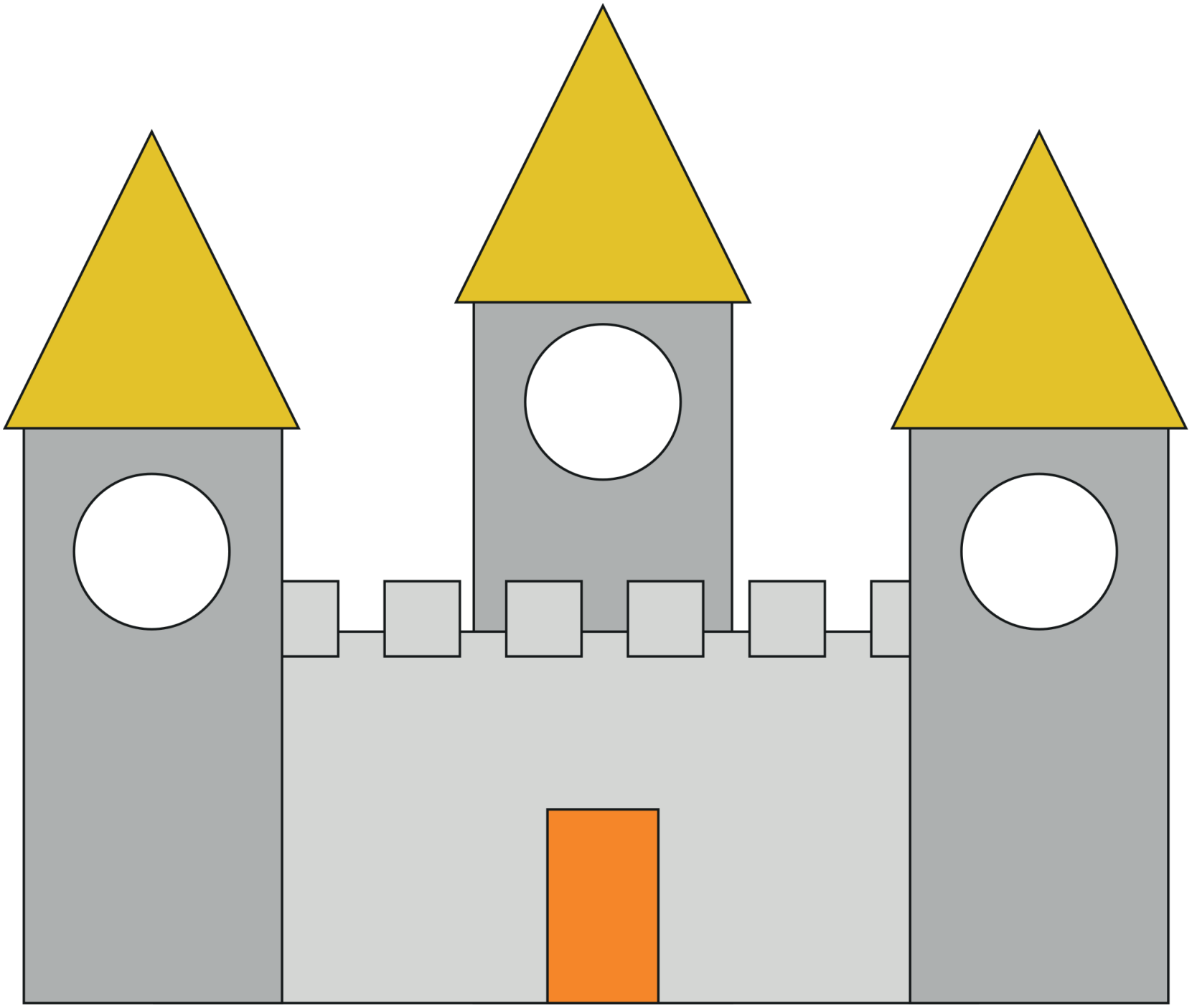

ilkokul1.com

GEOMETRİK EJDERHA

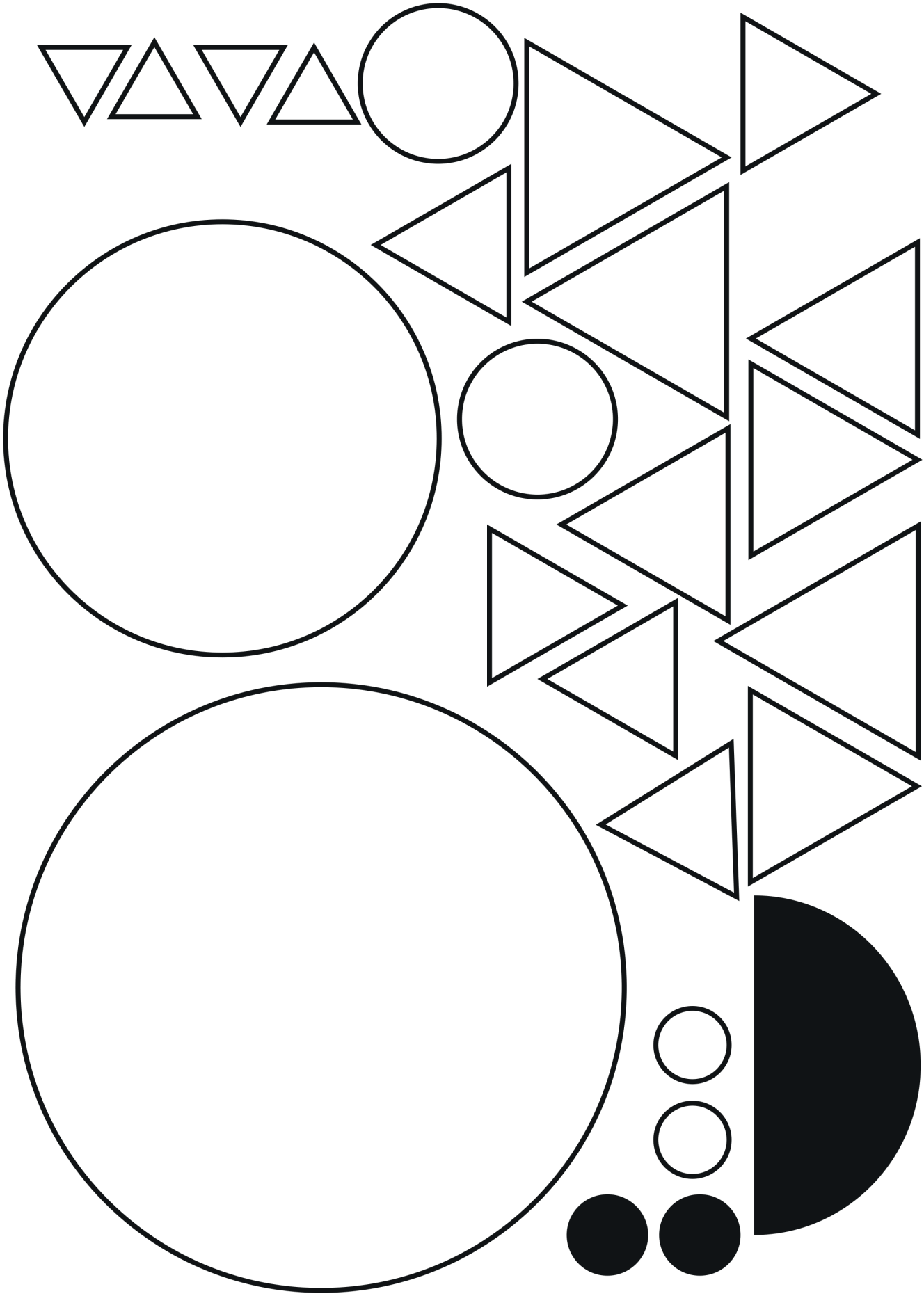

ilkokul1.com

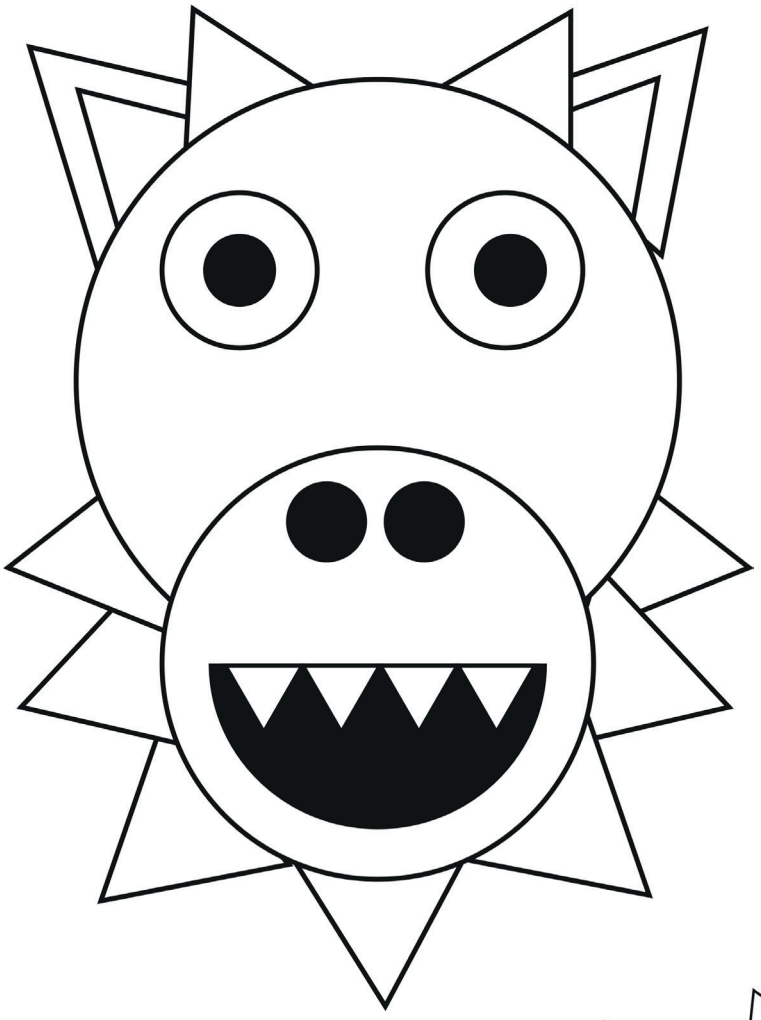

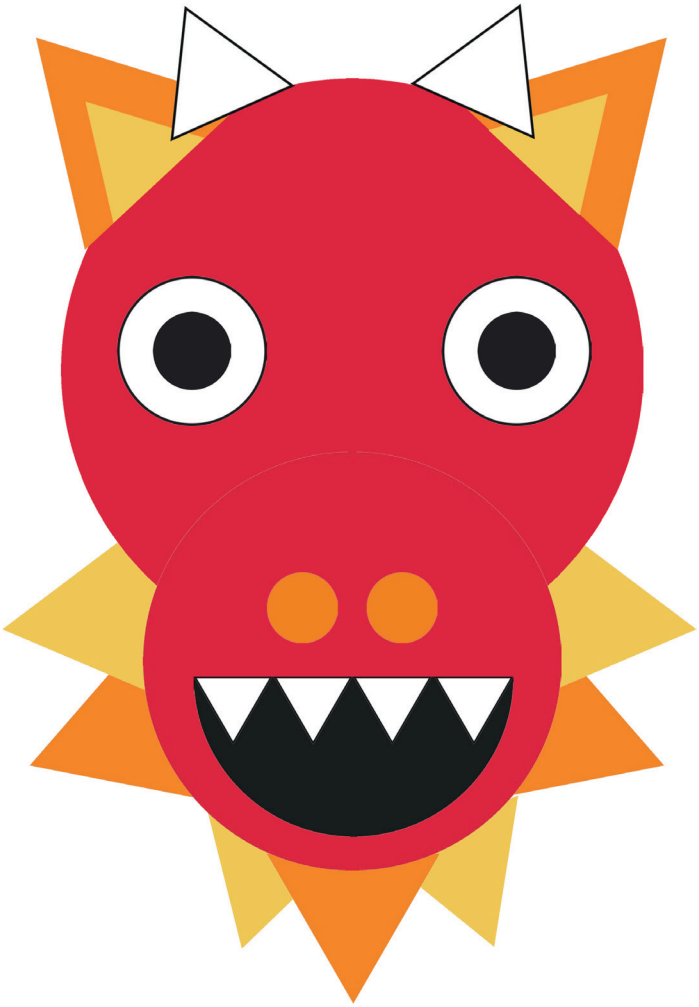

ilkokul1.com