ÇIKARMA MAKİNESİ

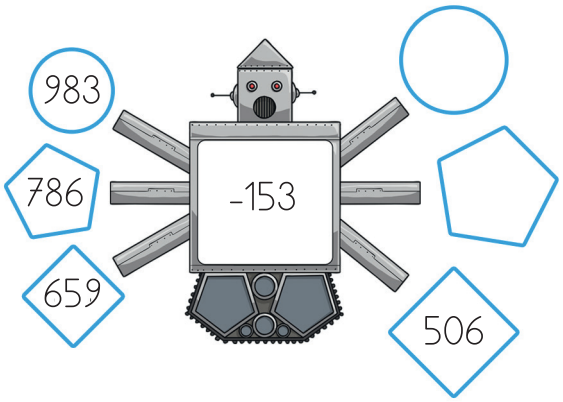

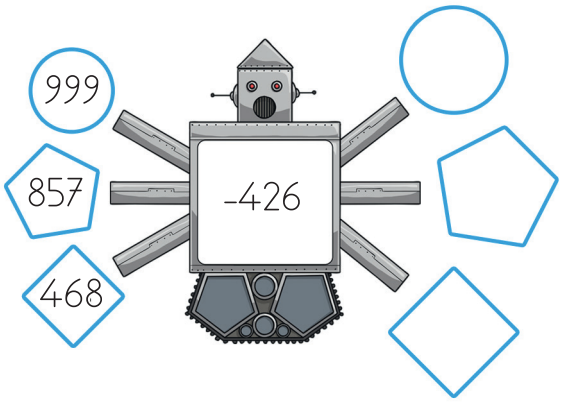

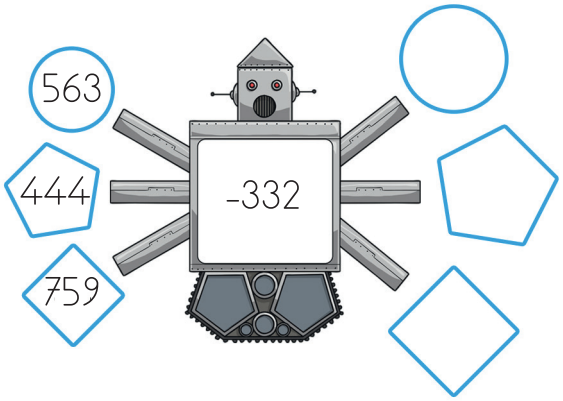

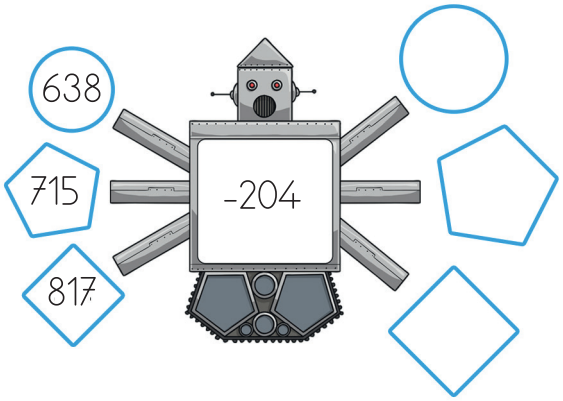

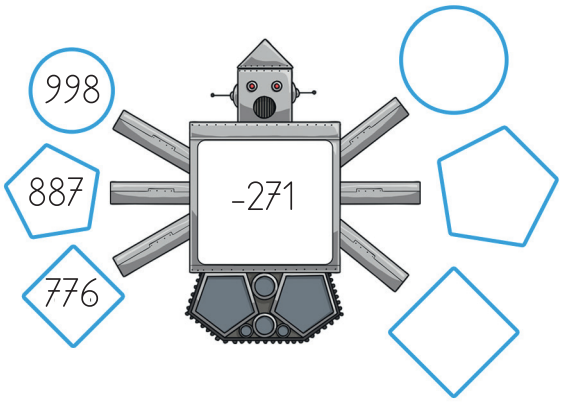

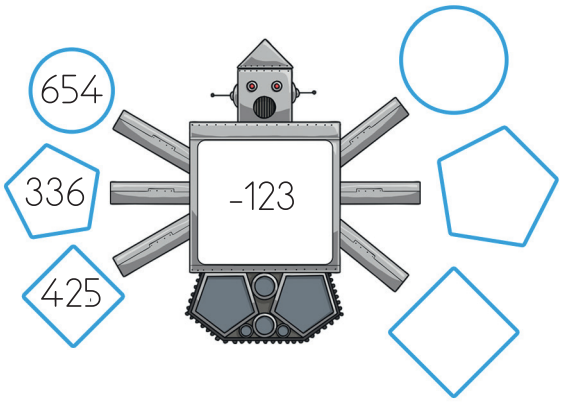

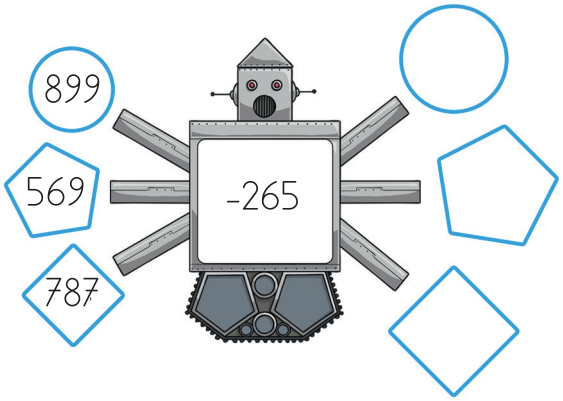

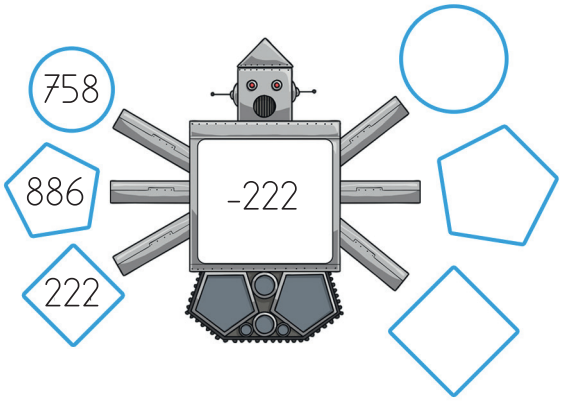

● Aşağıdaki geometrik cisimlerin içindeki sayılardan robotun üzerindeki sayıları çıkarınız. Bulduğunuz sonuçları örnekteki gibi yazınız.