KESKİN GÖZLERİMLE SAYMA YAPIYORUM

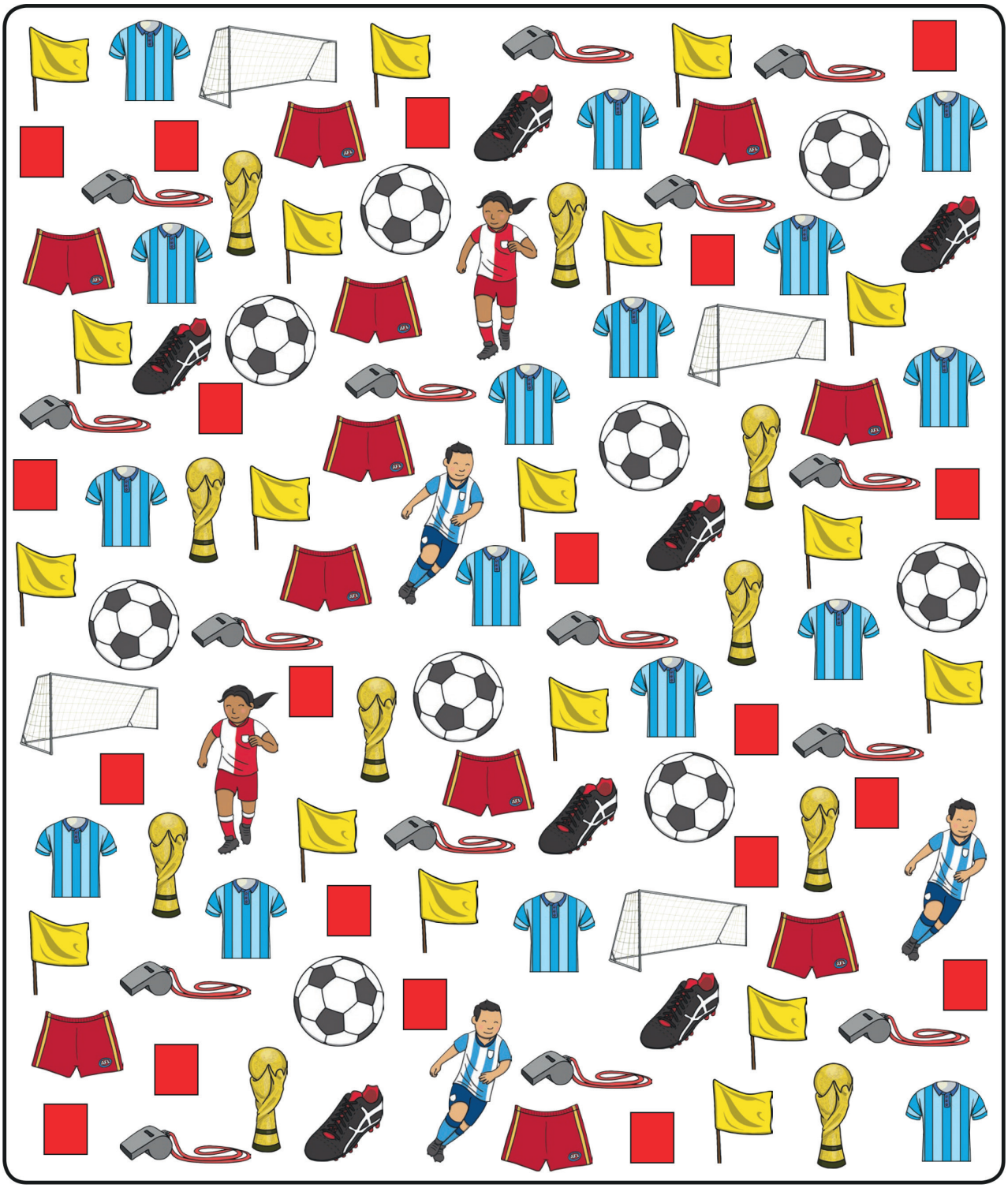

- Aşağıdaki resimdeki varlıkları sayıp kaçar tane olduklarını yazınız.

KESKİN GÖZLERİMLE SAYMA YAPIYORUM

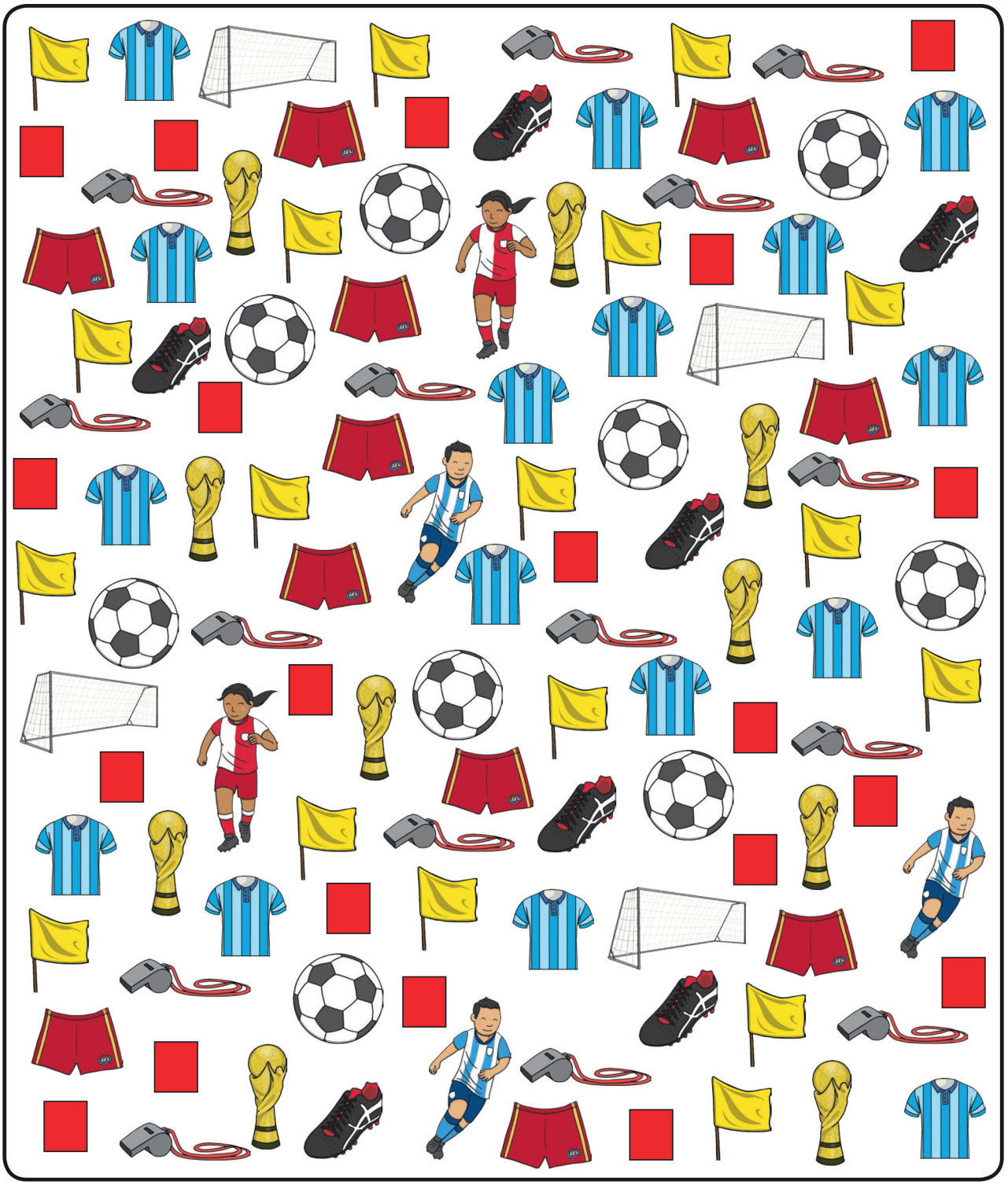

- Aşağıdaki resimdeki varlıkları sayıp kaçar tane olduklarını yazınız.

15	5	10	7	20
9	18	16	4	11

NOKTA BİRLEŞTİR VE BOYA

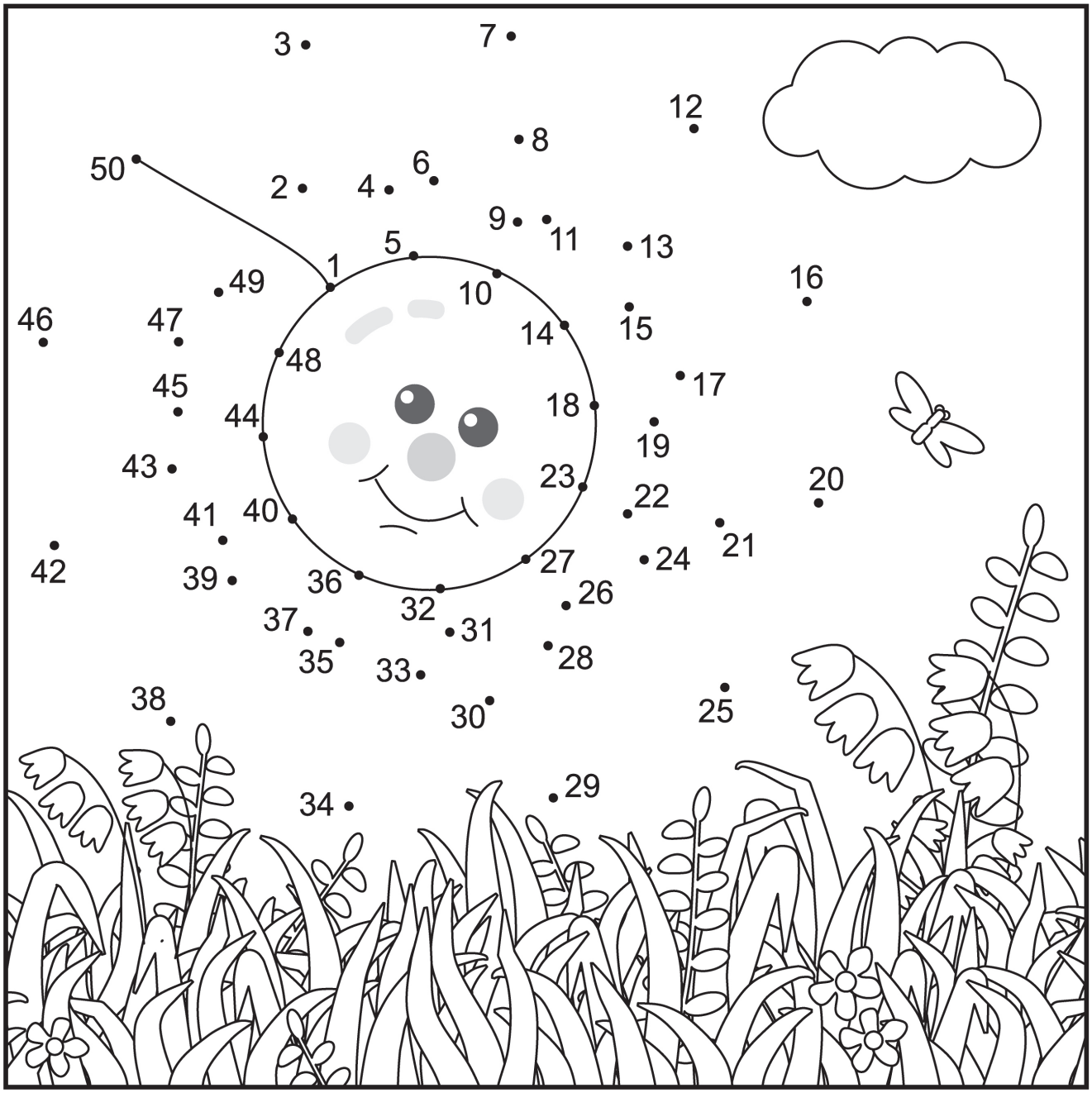

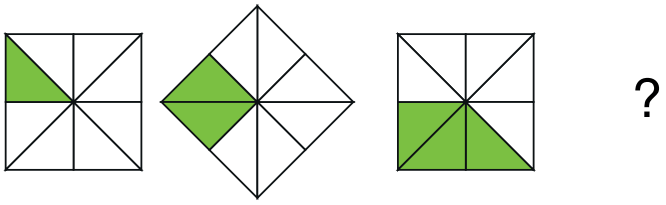

- Aşağıdaki soruda "?" yerine aşağıdaki şekillerden hangisi gelmelidir?

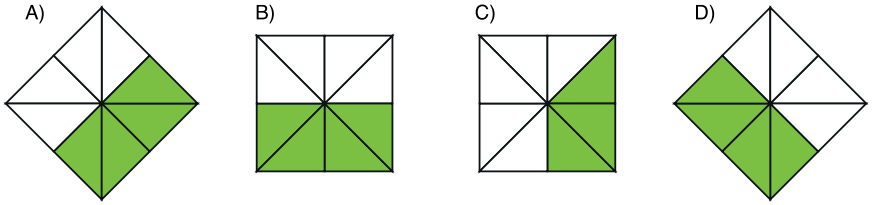

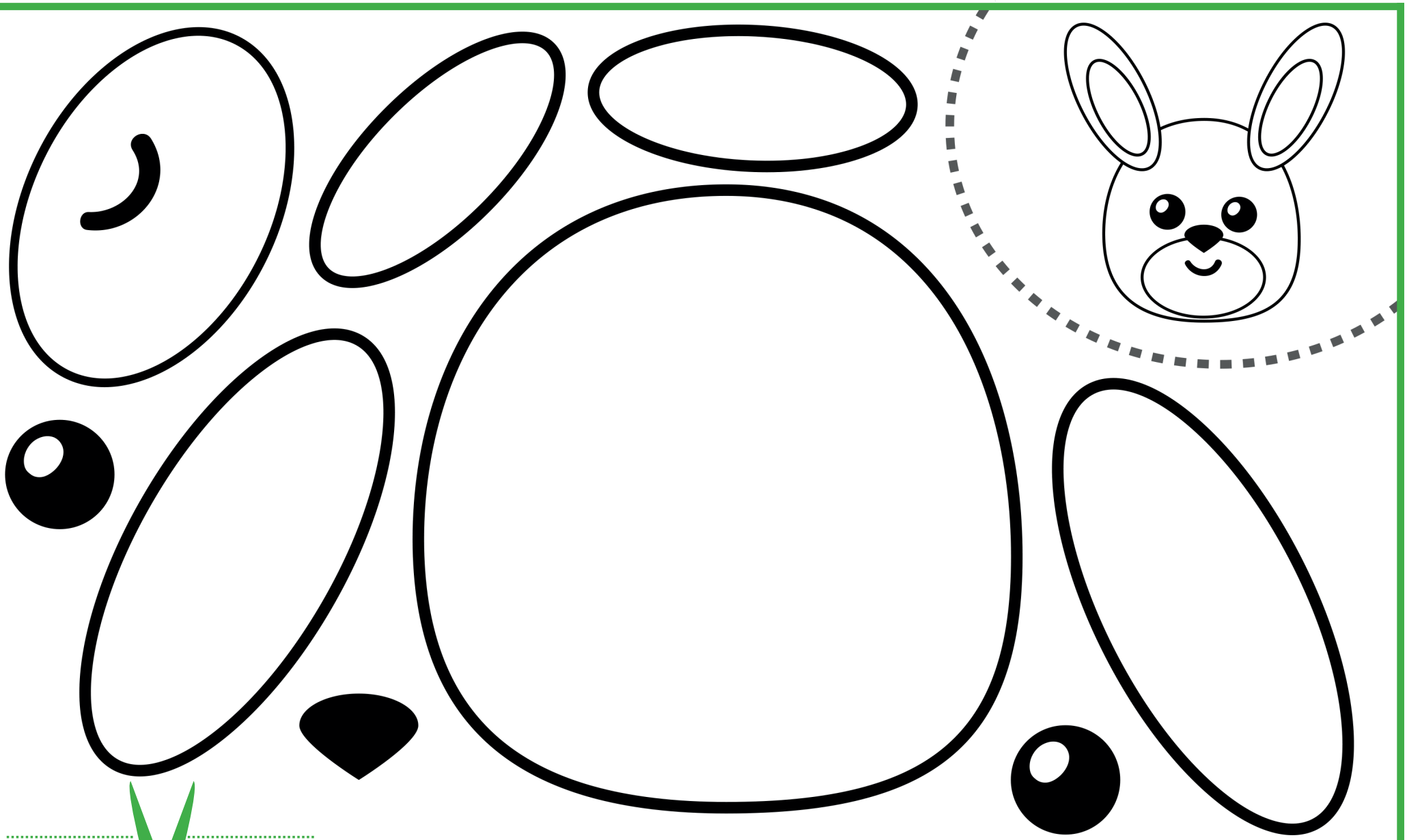

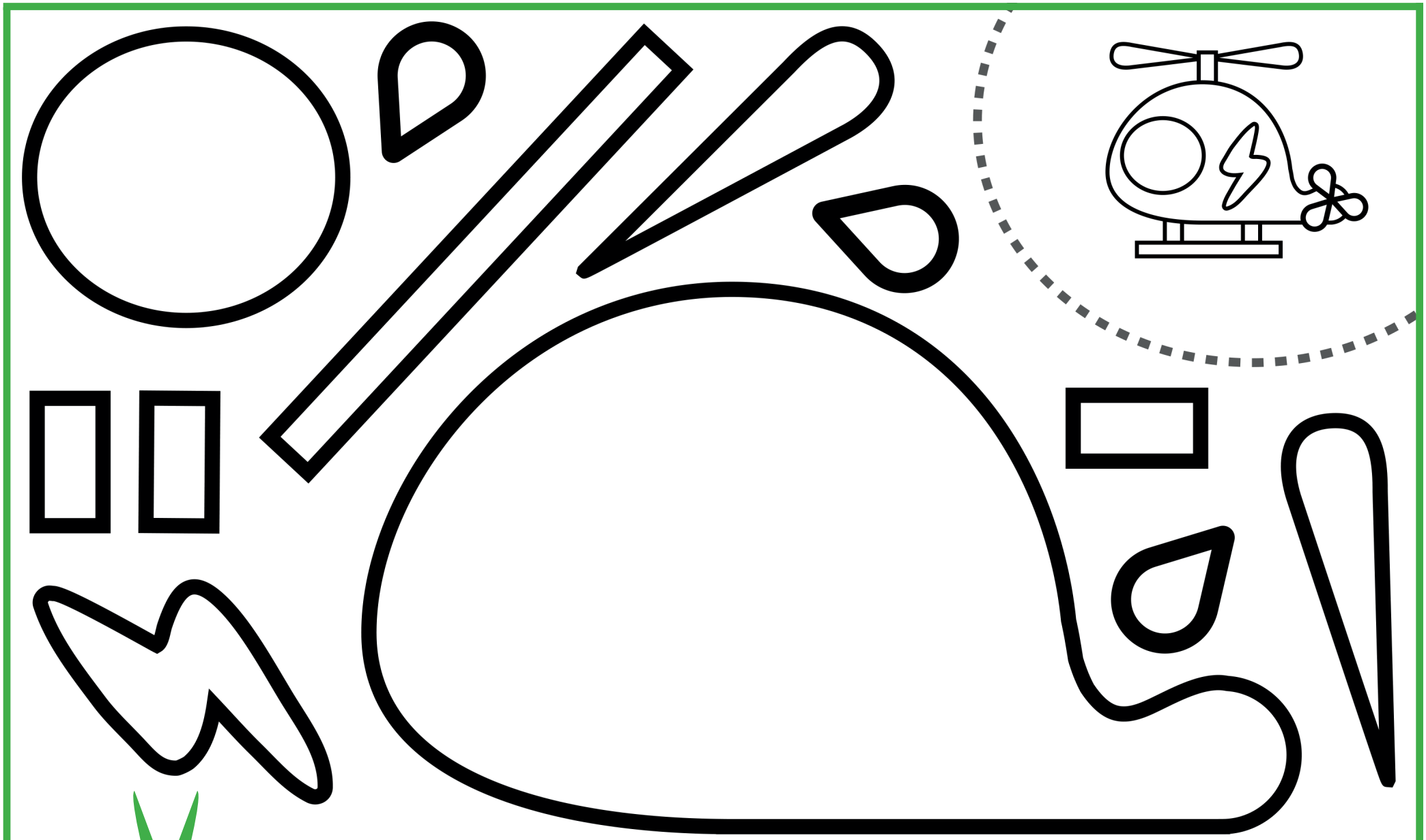

BOYA YAPIŞTIR

BOYA, KES VE YAPIŞTIR!
İSTER ŞABLONU KULLAN İSTERSEN HAYAL GÜCÜNÜ!

ilkokul1.com

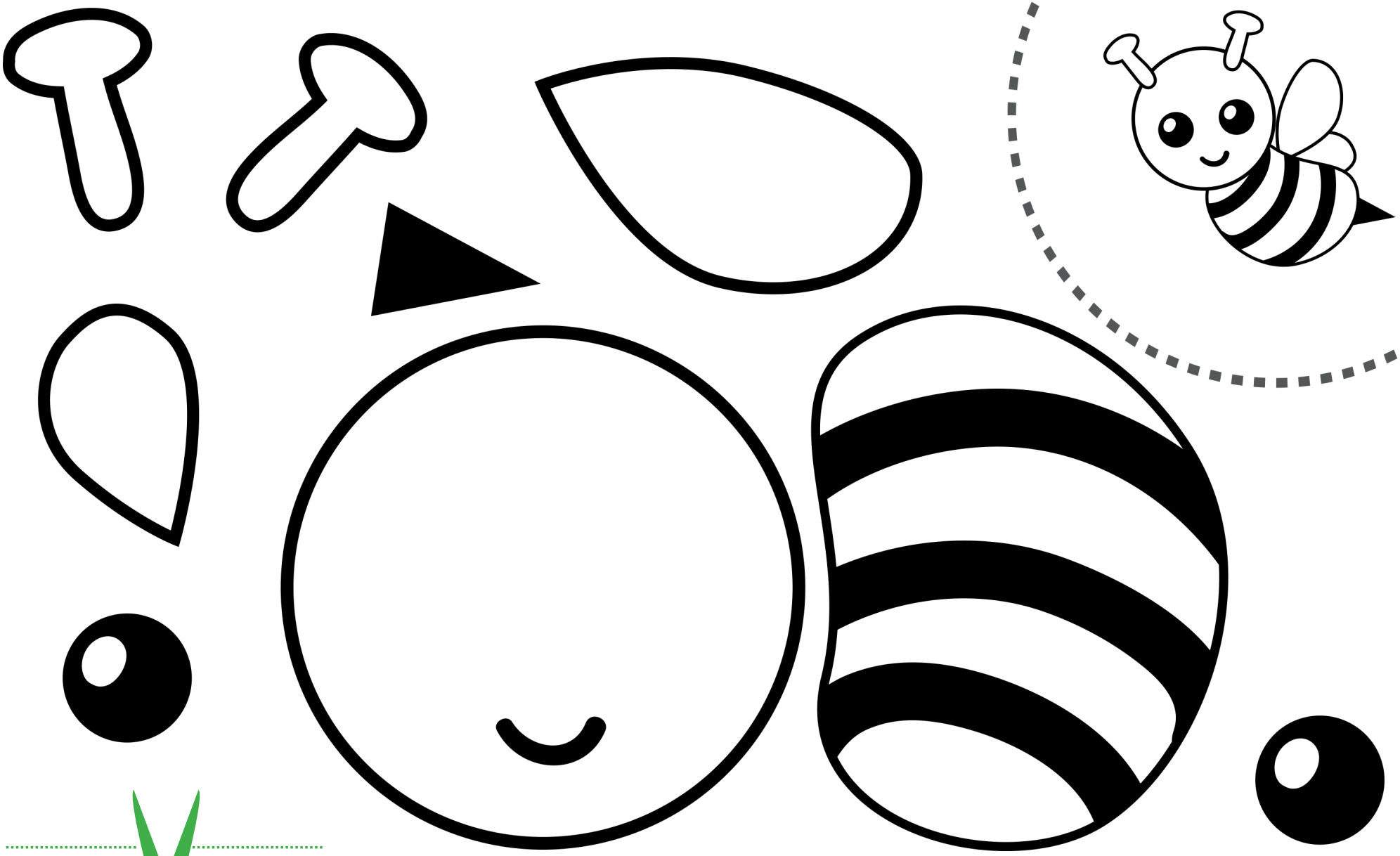

BOYA YAPIŞTIR

BOYA, KES VE YAPIŞTIR!

İSTERSEN SAĞ ÜSTTEKİ GİBİ, İSTERSEN HAYALİNDEKİNİ YAP!

ilkokul1.com

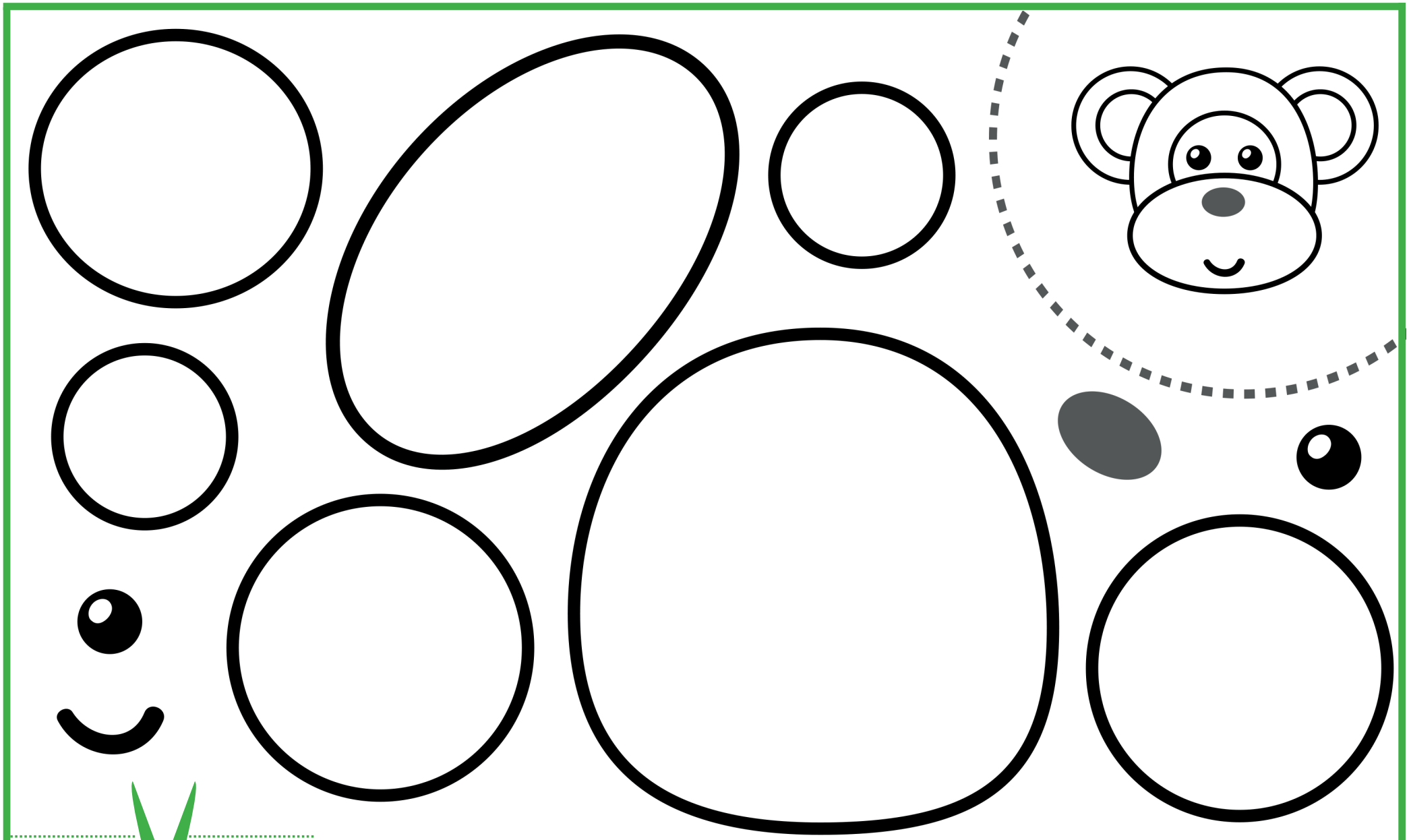

BOYA YAPIŞTIR

BOYA, KES VE YAPIŞTIR!

İSTER ŞABLONU KULLAN İSTERSEN HAYAL GÜCÜNÜ!

ilkokul1.com

BOYA YAPIŞTIR

BOYA, KES VE YAPIŞTIR!

İSTERSEN SAĞ ÜSTTEKİ GİBİ, İSTERSEN HAYALİNDEKİNİ YAP!

ilkokul1.com