SİMETRİ

- Aşağıdaki şekillerin verilen doğruya göre simetriğini çizelim

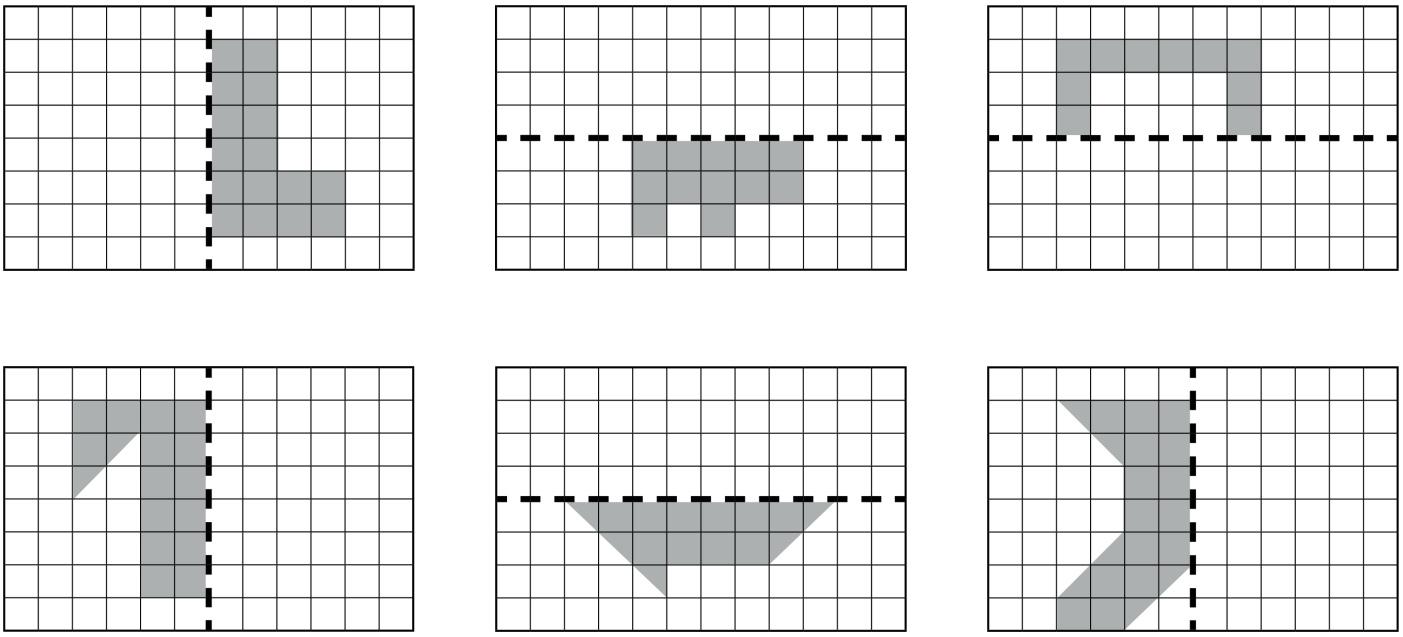

- Aşağıdaki şekillerin simetri doğrularını çizelim.

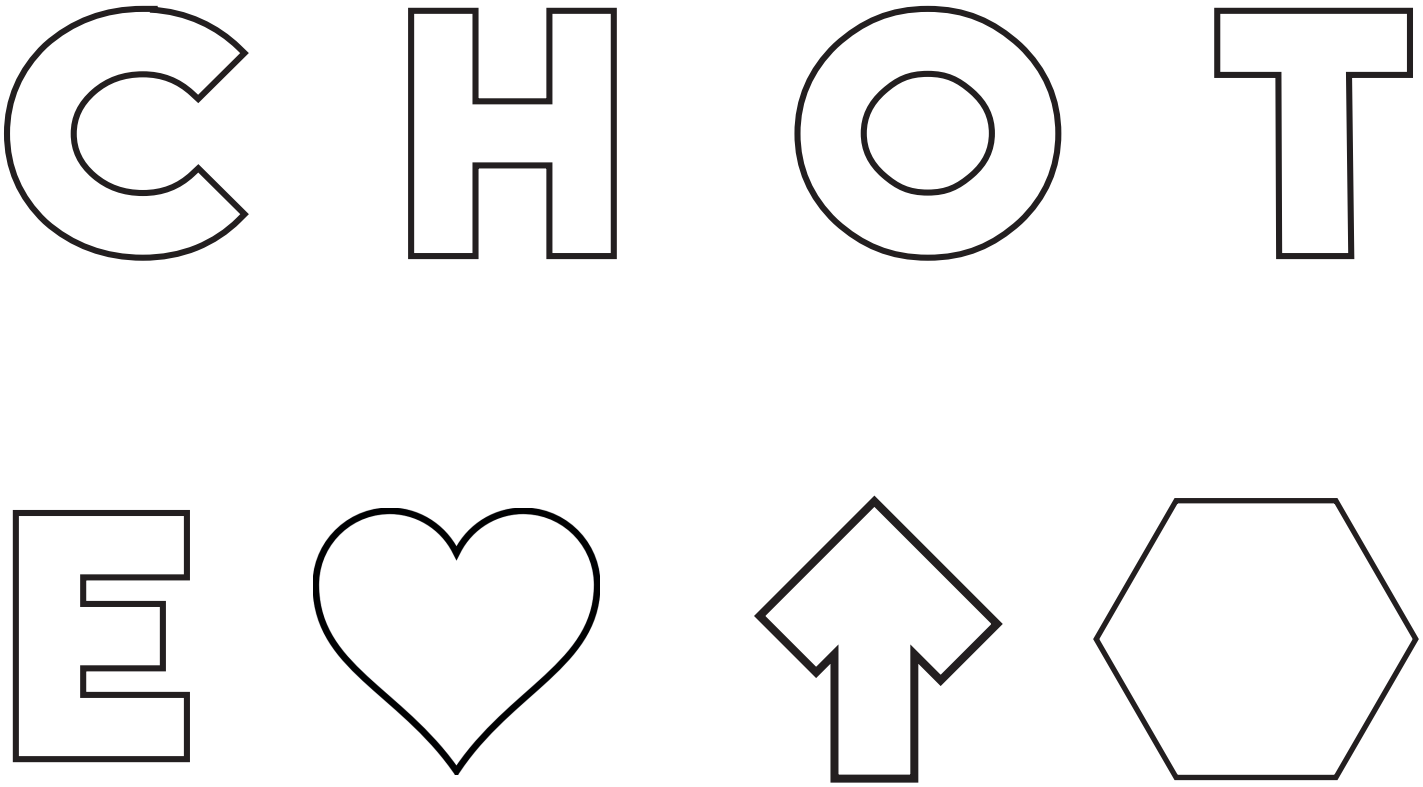

AYNA AYNA! SÖYLE BANA!

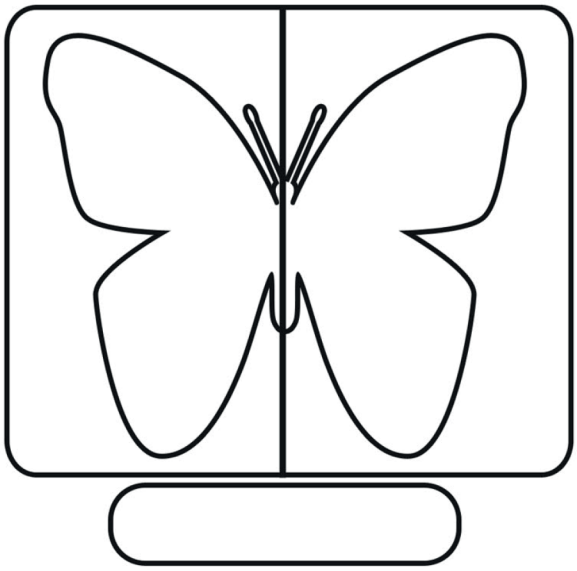

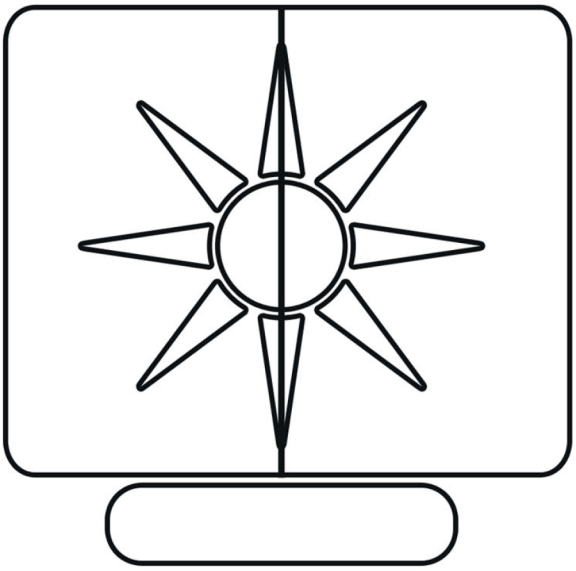

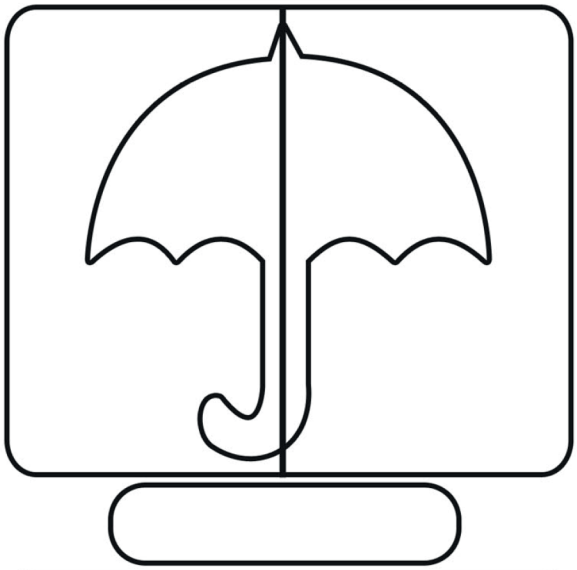

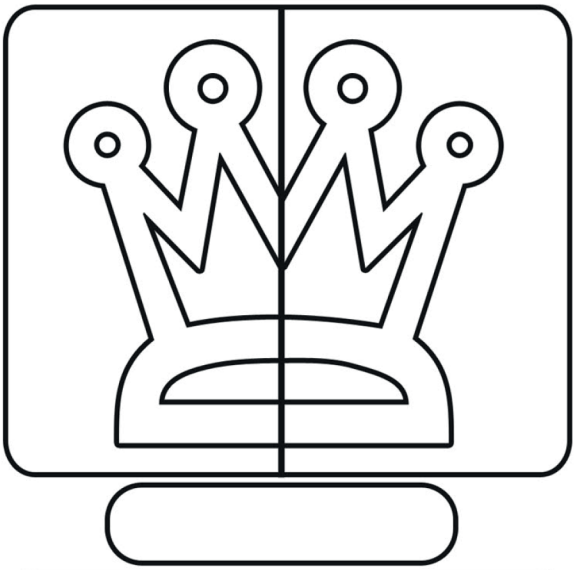

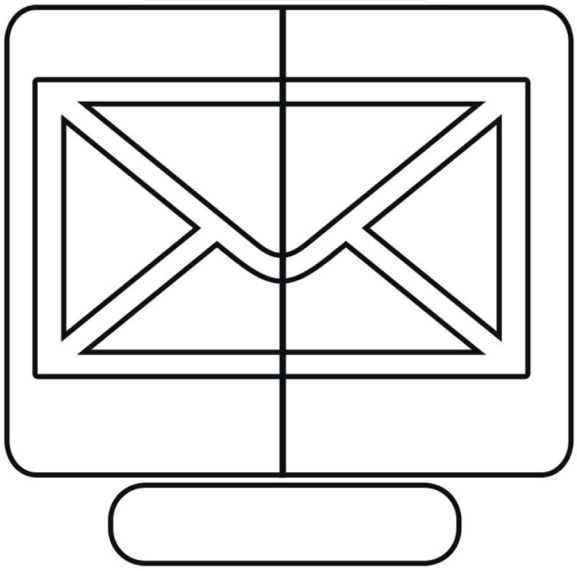

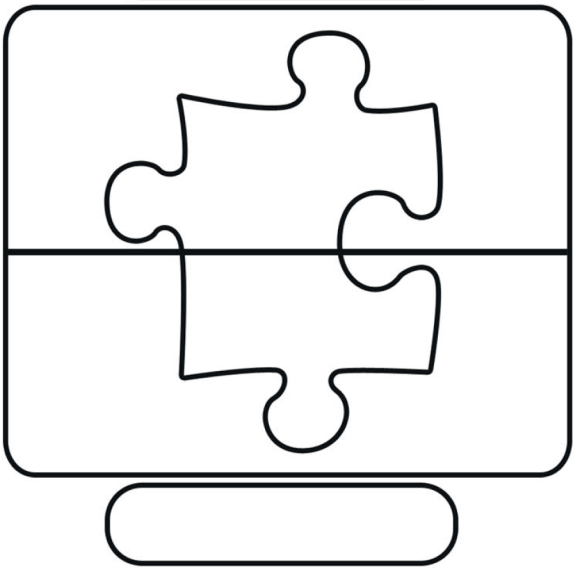

● Bir ayna yardımıyla aşağıdaki görsellerin simetrik olup olmadığını kontrol ediniz. Simetrik olanların altındaki kutucuğu maviye, simetrik olmayanların altındakileri kırmızıya boyayalım.

AYNA AYNA! SÖYLE BANA!

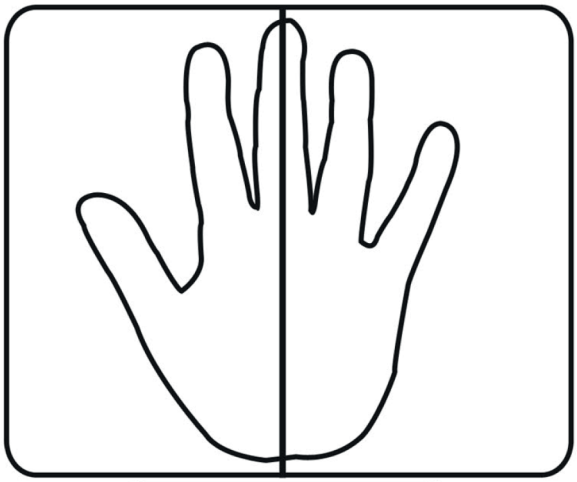

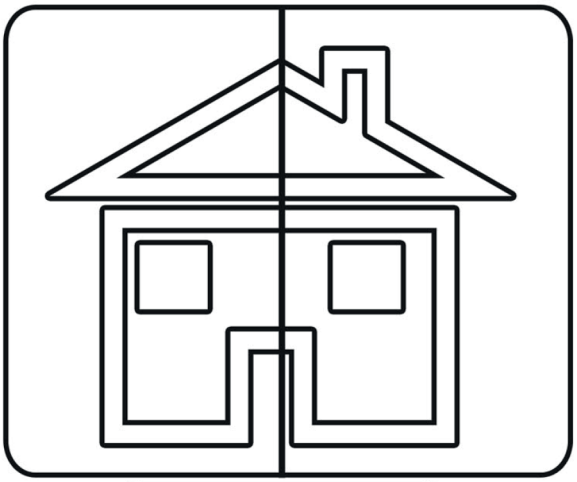

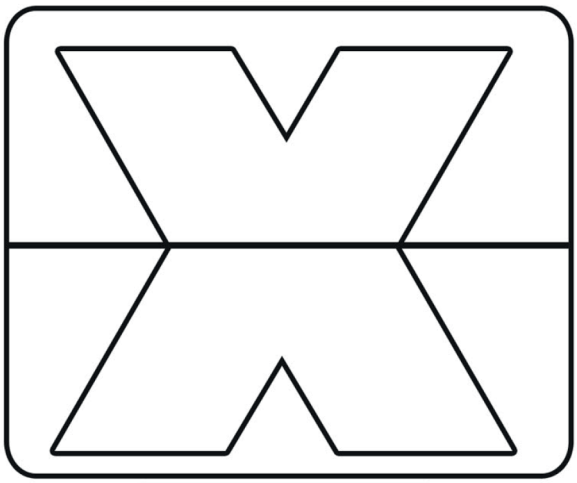

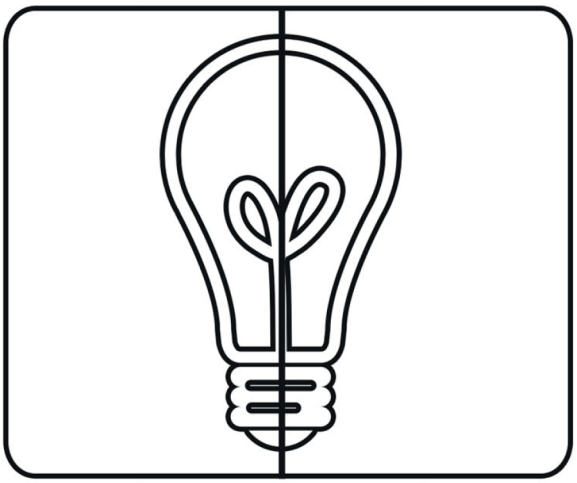

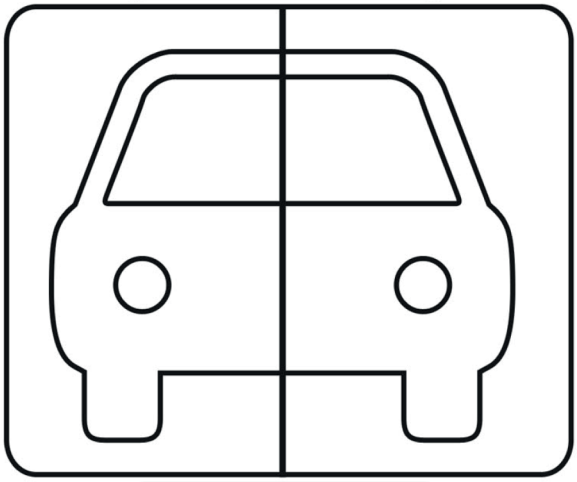

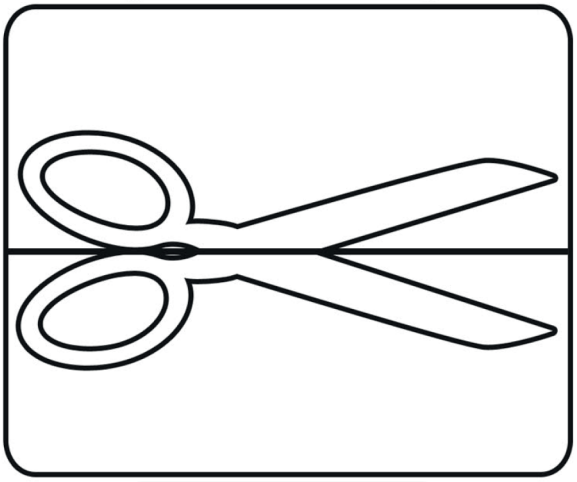

● Bir ayna yardımıyla aşağıdaki görsellerin simetrik olup olmadığını kontrol ediniz. Simetrik olanların altındaki kutucuğu maviye, simetrik olmayanların altındakileri kırmızıya boyayalım.

● Aşağıdaki görselleri simetrikleri ile aynı numarayı vererek eşleştirelim.

① BABA	○ SİMETRİ	⑧ ANNE
○ ANNE	⑤ TEKNE	○ MASAL
② MASAL	⑥ MASA	⑨ NAZIM
③ SİMETRİ	○ NAZIM	○ BABA
○ MASA	⑦ ELVAN	○ TEKER
④ TEKER	○ TEKNE	○ ELVAN

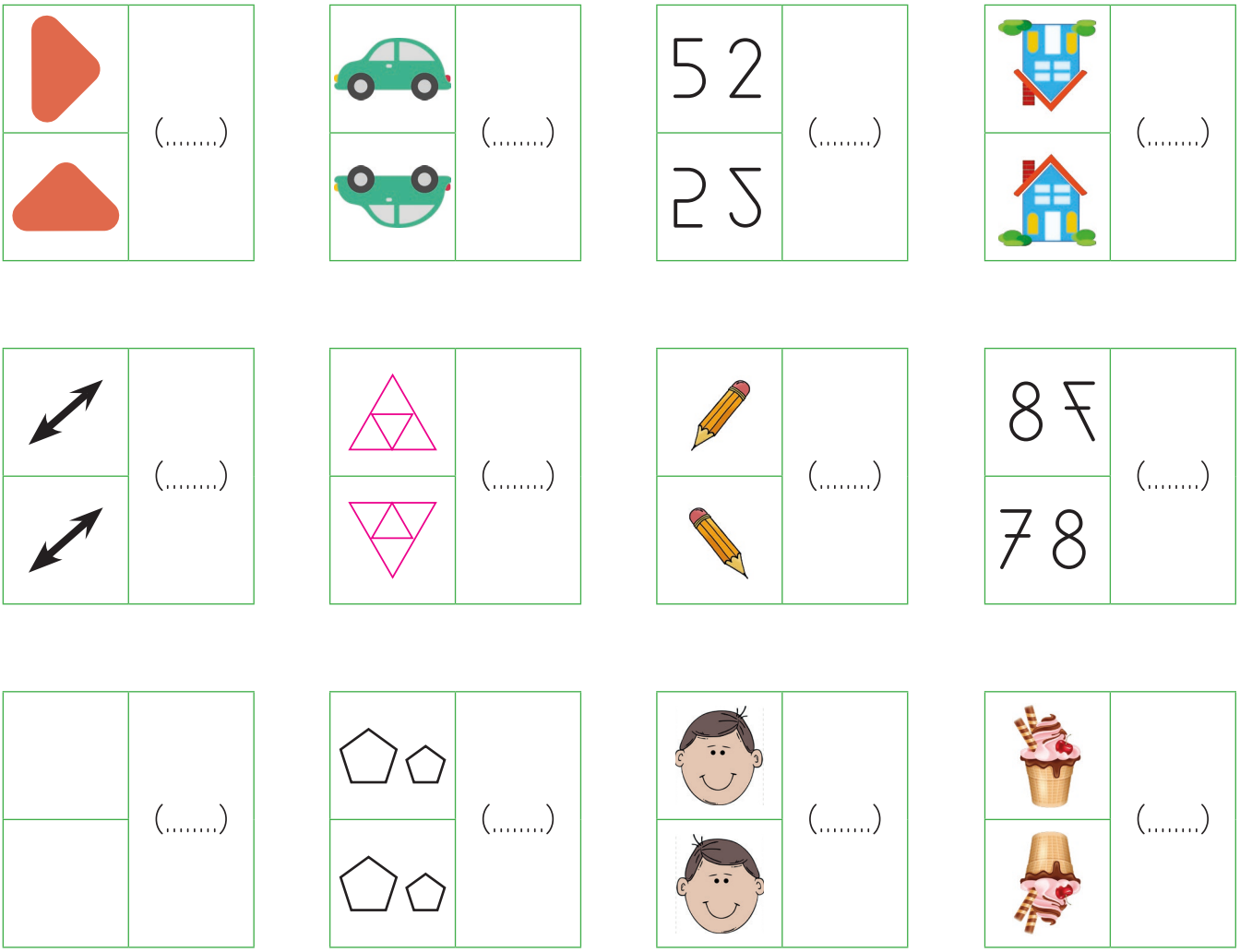

● Aşağıda aynada görüntüsü verilmiş olan şekiller doğruysa "D" yanlışsa "Y" yazınız.