ÜÇGEN, KARE VE DİKDÖRTGEN

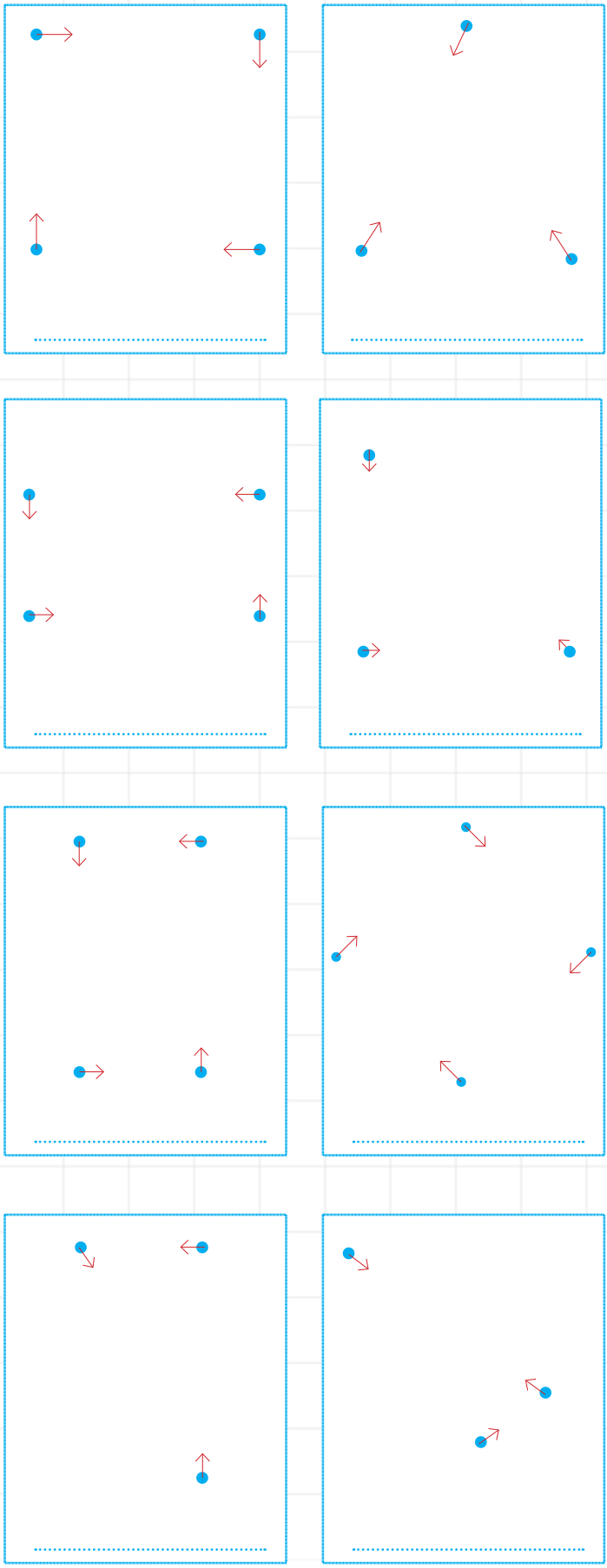

● Aşağıdaki noktaları cetvelle ok yönünde birleştirip oluşan şeklin adını yazınız.

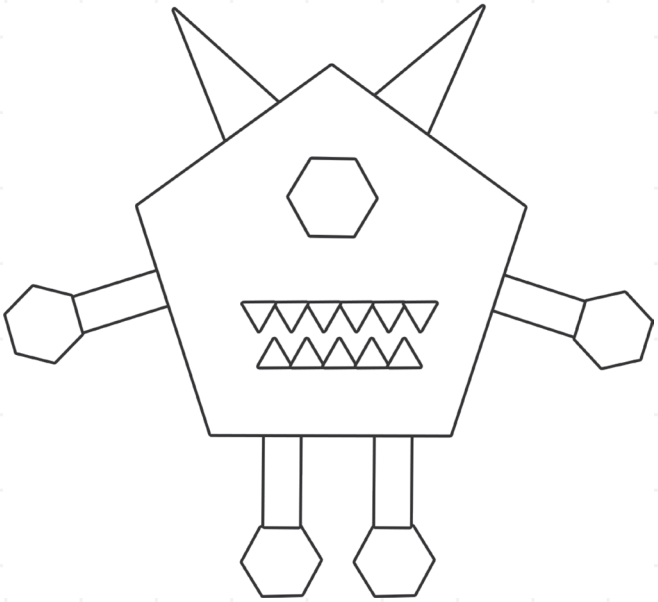

● Aşağıdaki resmi verilen yönergeye göre boyayınız.

Aşağıdaki resimde;
üç kenarı olan geometrik şekilleri maviye,
dört kenarı olanları kırmıziya,
beş kenarı ise yeşil renge boyayınız.
altı kenarı olanları turuncu rege boyayınız.

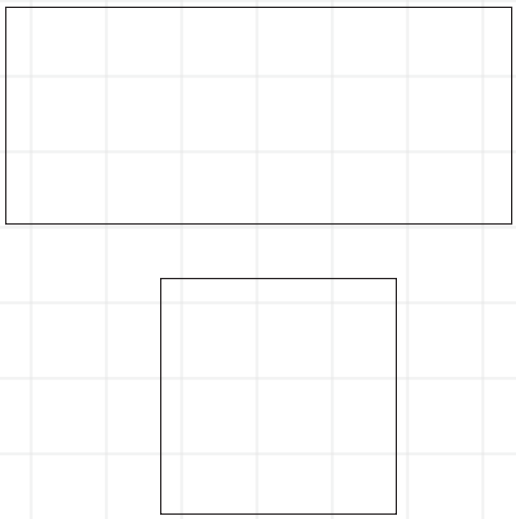

● Aşağıdaki kare ve dikdörtgenin köşelerini mavi nokta ile işaretleyiniz. Kenarlarını kırmızı kalemle çiziniz.

ilkokul1.com

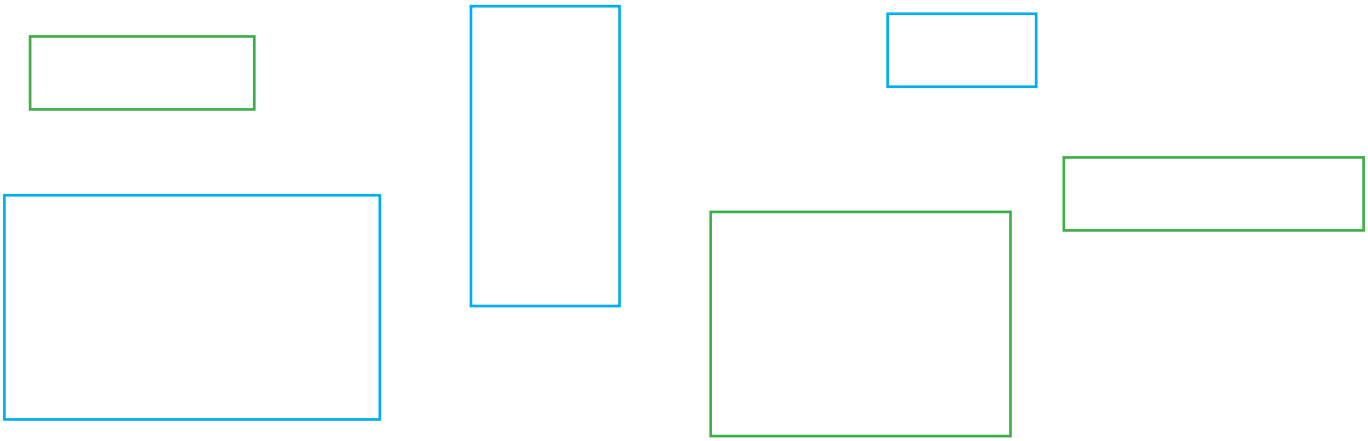

● Aşağıdaki dikdörtgenlerin kenar, köşe ve açılarını gösteriniz. Kenar uzunluklarını cetvelle ölçerek yazınız.

● Aşağıdaki kareli kağıda kenar uzunlukları verilen üçgenler çiziniz.

2 cm, 3 cm, 4 cm

3 cm, 3 cm, 4 cm

3 cm, 2 cm, 2 cm

3 cm, 3 cm, 3 cm

2 cm, 2 cm, 2 cm

3 cm, 3 cm, 2 cm

- Aşağıdaki kareli kağıda bir kenarının uzunluğu verilen kareler çiziniz.

2 cm

3 cm

4 cm

1 cm

- Aşağıdaki kareli kağıda belirtilen uzunluklarda dikdörtgenler çiziniz.

Uzun Kenar: 4 cm, Kısa Kenar 2 cm

Uzun Kenar: 4 cm, Kısa Kenar 3 cm

Uzun Kenar: 3 cm, Kısa Kenar 1 cm

Uzun Kenar: 3 cm, Kısa Kenar 2 cm

● Aşağıdaki şekillerden bazılarının köşegenleri çizilebiliyor. Bu şekillerin köşegenlerini cetvelle çiziniz. Köşegen sayılarını yazınız.

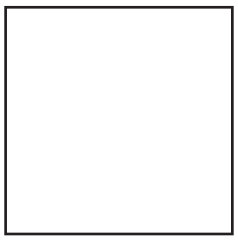

Köşegen Sayısı: .....

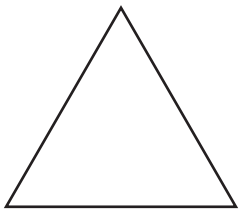

Köşegen Sayısı: .....

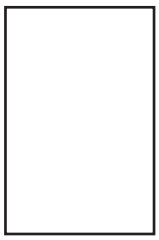

Köşegen Sayısı: .....

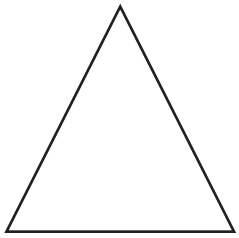

Köşegen Sayısı: .....

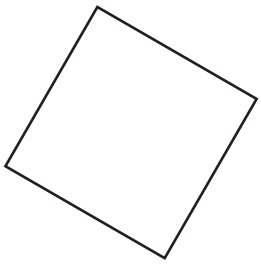

Köşegen Sayısı: .....

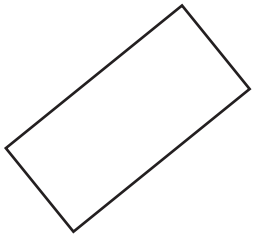

Köşegen Sayısı: .....

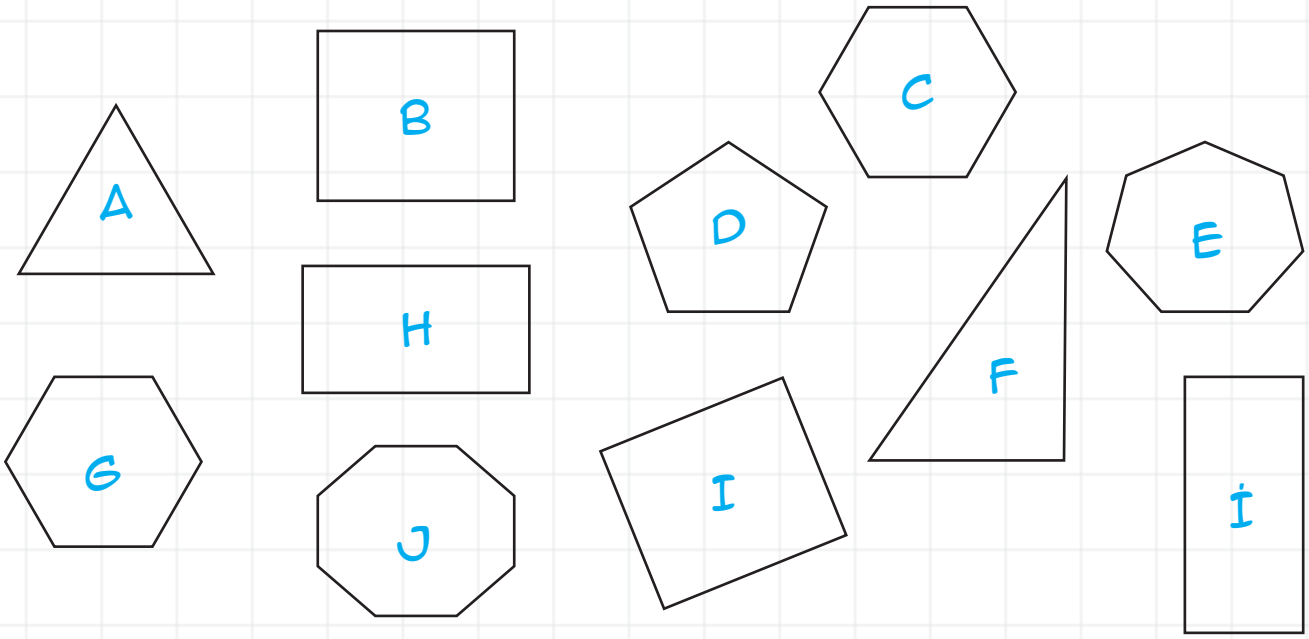

● Aşağıdaki geometrik şekilleri kenar sayılarına göre tabloda sınıflandırınız.

Üç Kenarlı Olanlar	Dört Kenarlı Olanlar	Beş Kenarlı Olanlar
Altı Kenarlı Olanlar	Yedi Kenarlı Olanlar	Sekiz Kenarlı Olanlar

ilkokul1.com