1.

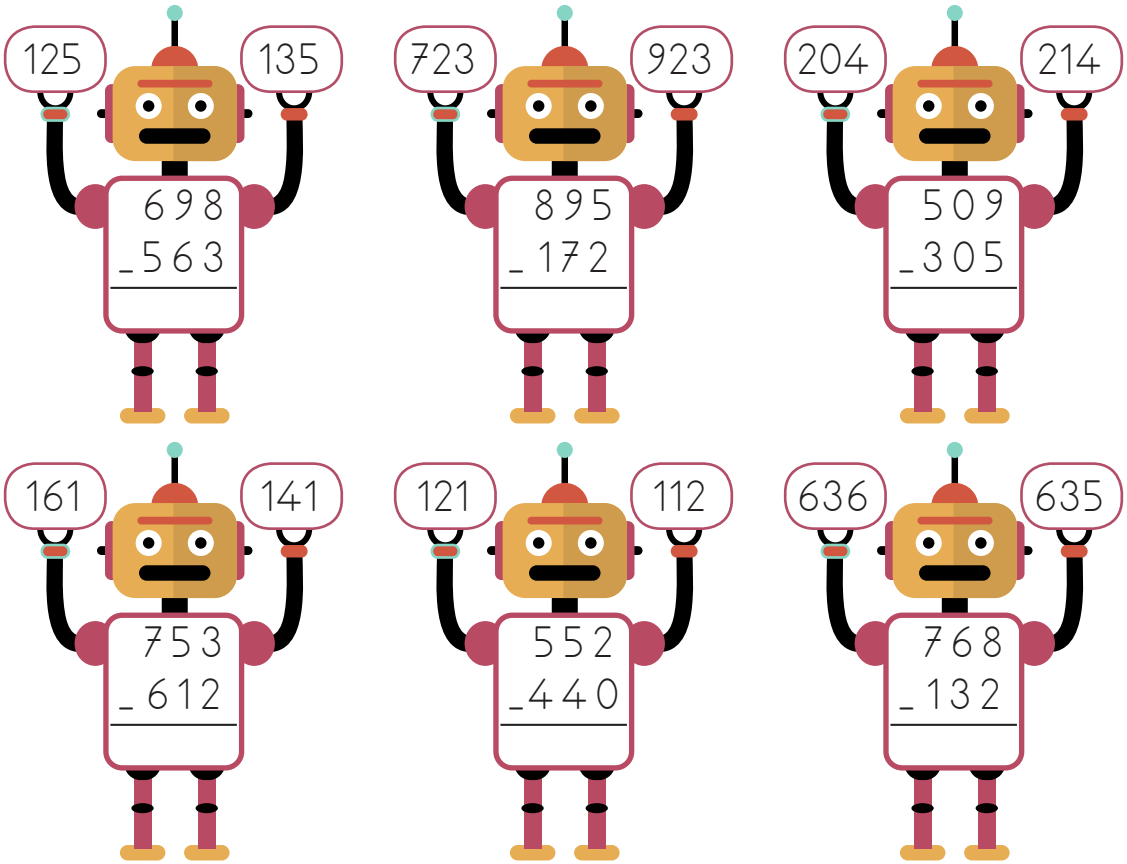

Aşağıdaki robotların üzerinde yazan işlemleri yapalım. Bulduğunuz sonucun yazılı olduğu kutucuğu boyayarak belirtelim.

2.

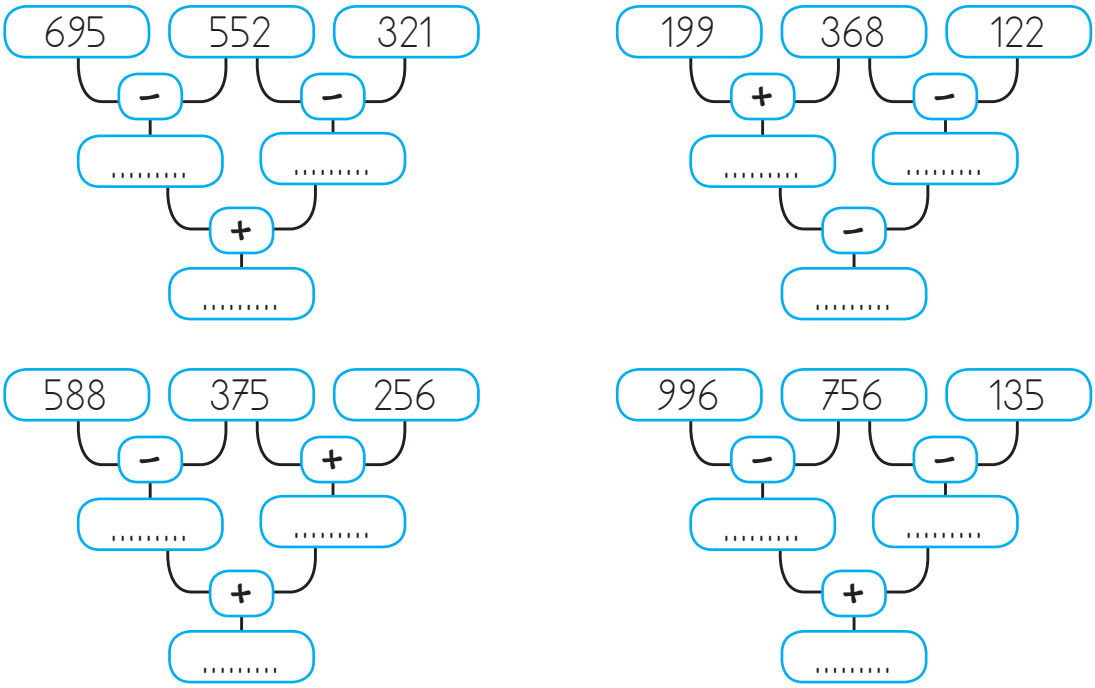

Aşağıdaki şemalarda verilen işlemleri yapalım.